16251335638099	16251335638099		0		
24657939209442					

1 of 100

100 TISSNET_Jan2017_GA_E

GENERAL AWARENESS

The ozone layer is found in _____.

- Thermosphere
- Exosphere
- Stratosphere
- Earth crust

Question not answered

The correct option is "Stratosphere"Score:- 1

2 of 100

107 TISSNET_Jan2017_GA_E

GENERAL AWARENESS

The Sachar committee was formed in 2005 to report on the social, economic and educational conditions of _____.

- SC
- ST
- OBC
- Muslims

Question not answered

The correct option is "Muslims"Score:- 1

3 of 100

112 TISSNET_Jan2017_GA_E

GENERAL AWARENESS

Over the year, in the GDP of India which sector's contribution increased significantly?

- Manufacturing Industry
- Agriculture
- Service Sector
- Mining

Question not answered

The correct option is "Service Sector"Score:- 1

4 of 100

121 TISSNET_Jan2017_GA_E

GENERAL AWARENESS

Who was the first Prime Minister of Bangladesh?

- Zia-ur-Rahman
- Mujib-ur-Rahman

- Tajuddin Ahmad
- Hasina Sheikh

Question not answered
The correct option is "Tajuddin Ahmad"Score:- 1

5 of 100
127 TISSNET_Jan2017_GA_E
GENERAL AWARENESS

Which is a regenerative organ in human body?

- Pancreas
- Kidney
- Lever
- Lungs

Question not answered
The correct option is "Lever"Score:- 1

6 of 100
132 TISSNET_Jan2017_GA_E
GENERAL AWARENESS

The dance form "Kathakalli" is from the state of _____.

- Andhra Pradesh
- Kerala
- Tamilnadu
- Maharashtra

Question not answered
The correct option is "Kerala"Score:- 1

7 of 100
138 TISSNET_Jan2017_GA_E
GENERAL AWARENESS

Dipa Karmakar is an Indian sportswoman associated with the following sport:-

- Gymnastics
- Badminton
- Cricket
- Snooker

Question not answered
The correct option is "Gymnastics"Score:- 1

8 of 100
123 TISSNET_Jan2017_GA_M
GENERAL AWARENESS

Voices Against 377 is a movement that addresses issues around:-

- Sati

- Acid attack victims
- Homosexuality
- Dowry

Question not answered

The correct option is "Homosexuality"Score:- 1

9 of 100

108 TISSNET_Jan2017_GA_M

GENERAL AWARENESS

Rowlatt Act, also known as the Black Bill was passed in the year:-

- 1929
- 1919
- 1939
- 1909

Question not answered

The correct option is "1919"Score:- 1

10 of 100

126 TISSNET_Jan2017_GA_M

GENERAL AWARENESS

Australian Antigen is related to _____.

- Brain function
- Kidney function
- Hepatitis B
- Lungs function

Question not answered

The correct option is "Hepatitis B"Score:- 1

11 of 100

125 TISSNET_Jan2017_GA_M

GENERAL AWARENESS

The case of Nitish Katara murder was adjudged by the trial court as a type of _____.

- Burglary
- Drug abuse
- Child abuse
- Honour killing

Question not answered

The correct option is "Honour killing"Score:- 1

12 of 100

124 TISSNET_Jan2017_GA_M

GENERAL AWARENESS

Vishakha judgement is a set of guidelines to deal with the cases of _____.

- Domestic Violence
- Manual Scavenging
- Trans gender concerns
- Sexual Harassment

Question not answered

The correct option is "Sexual Harassment"Score:- 1

13 of 100

114 TISSNET_Jan2017_GA_M

GENERAL AWARENESS

The Minimum Wages Act was first enacted in the year _____.

- 1948
- 1956
- 1960
- 1952

Question not answered

The correct option is "1948"Score:- 1

14 of 100

113 TISSNET_Jan2017_GA_M

GENERAL AWARENESS

The Atal Pension Yojana is floated especially for _____.

- North East people
- Tribal people
- Elderly people from unorganized sectors
- Government employees in industrial sector

Question not answered

The correct option is "Elderly people from unorganized sectors"Score:- 1

15 of 100

122 TISSNET_Jan2017_GA_M

GENERAL AWARENESS

Which of the following organization is not under UNO?

- OPEC
- WHO
- UNESCO
- ILO

Question not answered

The correct option is "OPEC"Score:- 1

16 of 100

104 TISSNET_Jan2017_GA_M

GENERAL AWARENESS

Which ruling do major nations abide by to reduce concentration of greenhouse gases?

- Geneva protocol
- Dallas regime
- Kyoto protocol
- Rio summit

Question not answered

The correct option is "Kyoto protocol"Score:- 1

17 of 100

111 TISSNET_Jan2017_GA_M

GENERAL AWARENESS

What is the share of Agriculture sector in the India's GDP in 2015-16?

- 15.35%
- 10.25%
- 4.35%
- 20.50%

Question not answered

The correct option is "15.35%"Score:- 1

18 of 100

106 TISSNET_Jan2017_GA_M

GENERAL AWARENESS

Which state does Irom Sharmila belong to?

- Manipur
- Meghalaya
- Tripura
- Assam

Question not answered

The correct option is "Manipur"Score:- 1

19 of 100

118 TISSNET_Jan2017_GA_M

GENERAL AWARENESS

Which terror organization is based in North Nigeria?

- ISIS
- Boko Haram
- Al Badr
- Haqqani Network

Question not answered

The correct option is "Boko Haram"Score:- 1

20 of 100

109 TISSNET_Jan2017_GA_M
GENERAL AWARENESS

Who, among the following, was known as 'Frontier Gandhi'?

- Abdul Wali Khan
- Abdul Ghaffar Khan
- Muhammed Ali Jinnah
- Maulana Azad

Question not answered
The correct option is "Abdul Ghaffar Khan"Score:- 1

21 of 100
120 TISSNET_Jan2017_GA_M
GENERAL AWARENESS

The Indus Water Treaty was signed between Indian Prime Minister Jawaharlal Nehru and the President of Pakistan _____.

- Yahya Khan
- Zulfikar Ali Bhuttoo
- Ayub Khan
- Iskander Mirza

Question not answered
The correct option is "Ayub Khan"Score:- 1

22 of 100
116 TISSNET_Jan2017_GA_M
GENERAL AWARENESS

The provision for women's empowerment in the National Food Security Act, 2013 is:-

- Separate ration cards for adult women in eligible households
- Allocation of 10 kg extra food grain for women headed households
- Issue of ration card in the name of adult women in eligible households
- None of the above

Question not answered
The correct option is "Issue of ration card in the name of adult women in eligible households"Score:- 1

23 of 100
110 TISSNET_Jan2017_GA_M
GENERAL AWARENESS

The book Poverty and Un-British Rule in India was written by:-

- Dadabhai Naoroji
- R.C. Dutt
- Gopal Krishna Gokhale
- Balgangadhar Tilak

Question not answered
The correct option is "Dadabhai Naoroji"Score:- 1

24 of 100
103 TISSNET_Jan2017_GA_M
GENERAL AWARENESS

_____ is a permit which allows a country to produce a certain amount of carbon emission.

- Carbon credit
- Carbon rating
- Carbon trading
- Carbon dating

Question not answered
The correct option is "Carbon credit"Score:- 1

25 of 100
117 TISSNET_Jan2017_GA_M
GENERAL AWARENESS

Which of the following is an instance of indirect taxation in India?

- Income Tax
- Goods and Services Tax
- Corporate Tax
- All of the above

Question not answered
The correct option is "Goods and Services Tax"Score:- 1

26 of 100
115 TISSNET_Jan2017_GA_M
GENERAL AWARENESS

The holders of forest rights under the recognition of Forest Rights Act, 2006 are empowered to:-

- Lease land to mining companies
- Provide contract for felling timber
- Protect wildlife and biodiversity
- All of the above

Question not answered
The correct option is "Protect wildlife and biodiversity"Score:- 1

27 of 100
105 TISSNET_Jan2017_GA_M
GENERAL AWARENESS

The 1857 first war of Independence is also called _____.

- Salt Satyagraha
- Quit India Movement
- Civil Disobedience
- Indian Mutiny

Question not answered

The correct option is "Indian Mutiny"Score:- 1

28 of 100

119 TISSNET_Jan2017_GA_M

GENERAL AWARENESS

The International treaty namely NPT is related to _____.

- Narcotics and Psychotropic substances
- Human trafficking
- Nuclear weapons
- Chemical weapons

Question not answered

The correct option is "Nuclear weapons"Score:- 1

29 of 100

101 TISSNET_Jan2017_GA_M

GENERAL AWARENESS

Which green house gas is a result of rapid industrial expansion?

- Nitrogen oxide
- Chlorofluorocarbons
- Carbon dioxide
- Methane

Question not answered

The correct option is "Chlorofluorocarbons"Score:- 1

30 of 100

102 TISSNET_Jan2017_GA_M

GENERAL AWARENESS

'Operation Flood' launched in 1970, was related to:-

- Energy production
- Dam construction
- Wheat production
- Dairy development

Question not answered

The correct option is "Dairy development"Score:- 1

31 of 100

128 TISSNET_Jan2017_GA_M

GENERAL AWARENESS

Among which tribal group in India is the practice of matriliny followed?

- Khasi
- Garasia
- Mina
- Bhil

Question not answered
The correct option is "Khasi"Score:- 1

32 of 100

129 TISSNET_Jan2017_GA_M
GENERAL AWARENESS

The objective of Board of Industrial and Financial Reconstruction is to address issues of:-

- Managing conflicts between labour and management
- Tax related disputes
- Engagement of Child labour in industry
- Revival of sick industrial units

Question not answered
The correct option is "Revival of sick industrial units"Score:- 1

33 of 100

130 TISSNET_Jan2017_GA_M
GENERAL AWARENESS

The scheme ESI is related to:-

- Wages
- Social security and health Insurance
- Retrenchment dispute
- Pension

Question not answered
The correct option is "Social security and health Insurance"Score:- 1

34 of 100

131 TISSNET_Jan2017_GA_M
GENERAL AWARENESS

Which of the following was the official entry from India to the OSCARS in 2016?

- Liar's Dice
- Court
- Sairat
- Visaranai

Question not answered
The correct option is "Visaranai"Score:- 1

35 of 100

133 TISSNET_Jan2017_GA_M
GENERAL AWARENESS

Who is the author of the book "Aadhe Adhure"?

- Chetan Bhagat
- Nikita Singh
- Mohan Rakesh

Amit Chaudhary

Question not answered

The correct option is "Mohan Rakesh"Score:- 1

36 of 100

134 TISSNET_Jan2017_GA_M

GENERAL AWARENESS

Which of the following is not a traditional Kathak Gharana?

Luckhnow gharana

Jaipur gharana

Bikaner gharana

Benaras gharana

Question not answered

The correct option is "Bikaner gharana"Score:- 1

37 of 100

135 TISSNET_Jan2017_GA_M

GENERAL AWARENESS

Which of the following is winner of Ramon Magsaysay Award for 2016?

Kailash Satyarthi & Malala Yousafzai

Medha Patkar & Aruna Roy

Thodur M. Krishna & Bezwada Wilson

Sanjeev Chaturvedi & Rajendra Singh

Question not answered

The correct option is "Thodur M. Krishna & Bezwada Wilson"Score:- 1

38 of 100

136 TISSNET_Jan2017_GA_M

GENERAL AWARENESS

Which committee is appointed by Supreme Court of India to give recommendation on functioning of BCCI?

Sacchar committee

Singhvi Committee

Varma committee

Lodha Committee

Question not answered

The correct option is "Lodha Committee"Score:- 1

39 of 100

137 TISSNET_Jan2017_GA_M

GENERAL AWARENESS

Who was the women's single's badminton champion at Rio Olympic this year?

Goh Liu Ying

Nozomi Okuhara

- Christinna Pedersen
- Carolina Marin

Question not answered
The correct option is "Carolina Marin"Score:- 1

40 of 100
139 TISSNET_Jan2017_GA_M
GENERAL AWARENESS

Which of the following Computer language is used for Artificial Intelligence?

- PROLOG
- BASIC
- COBOL
- FOTRAN

Question not answered
The correct option is "PROLOG"Score:- 1

41 of 100
107 TISSNET_Jan2017_Logical Reasoning_E
LOGICAL REASONING

All the members of a national club participate either in the Badminton or the Chess competition. 2100 members participate in the Chess, 1750 participate in the Badminton and 1100 participates in both the games. How many members does the national club have?

- 3250
- 2750
- 2200
- 3750

Question not answered
The correct option is " 2750"

Score:- 1

42 of 100
108 TISSNET_Jan2017_Logical Reasoning_E
LOGICAL REASONING

Set A is a collection of first 10 whole numbers. Set B is a collection of first 10 natural numbers. How many number/s is/are not common to both set A and set B?

- 3
- 2
- 0
- 1

Question not answered
The correct option is "2"

Score:- 1

43 of 100

109 TISSNET_Jan2017_Logical Reasoning_E
LOGICAL REASONING

Pushpa is the mother of Kamla. Kamla is the sister of Dilip. Dilip is the father of Jimmy. How is Pushpa related to Jimmy?

- Aunt
- Sister
- Mother
- Grand mother

Question not answered
The correct option is " Grand mother"

Score:- 1

44 of 100

110 TISSNET_Jan2017_Logical Reasoning_M
LOGICAL REASONING

In a certain group of families living together in a certain locality of Bangalore, 35% families own a smart television and 25% own a luxury hutch-back. 55% families own neither a smart television nor a luxury hutch-back. 15 families own both a smart television and a luxury hutch-back. How many families are there in the group?

- 133
- 100
- 120
- 150

Question not answered
The correct option is " 100"

Score:- 1

45 of 100

111 TISSNET_Jan2017_Logical Reasoning_M
LOGICAL REASONING

Ajay: "Prajita occupies 7th position from the top in Economics test in our class"

Raju: "Yes, you are correct and Prajita also occupies 35th position from the bottom in the same test"

Ajay and Raju study in the same class with Prajita and "N" others. Find the total number of students in the class, other than Prajita, Raju and Ajay.

- 38
- 34
- 41
- 44

Question not answered
The correct option is " 38"

Score:- 1

46 of 100

112 TISSNET_Jan2017_Logical Reasoning_M

LOGICAL REASONING

A cuboid of dimensions (8 cm. x 6 cm. x 5 cm.) is painted RED on the pair of opposite surfaces of dimensions (8 cm. x 6 cm.). Remaining two opposite surfaces of dimensions (8cm. x 5 cm.) are painted BLACK. And two surfaces of dimensions (6 cm. x 5 cm.) are painted with BLUE colors. Now the block is divided among smaller cubes of dimensions (1 cm. x 1 cm. x 1 cm.). In how many of the small cubes all the three colors appear?

- 16
- 48
- 22
- 8

Question not answered

The correct option is " 8"

Score:- 1

47 of 100

113 TISSNET_Jan2017_Logical Reasoning_M

LOGICAL REASONING

In the question given below, statements are followed by inferential conclusions. The conclusion, which can be derived without supposing anything else, i.e. without adding anything extra to the statement (s), is your answer.

Very soon, there are chances that electricity tariff would be hiked. This proposal will bring about a sharp increase for the domestic consumers and marginal increase for the industrial consumers.

- If this proposal is accepted, then domestic output will get positively affected.
- At present there is a disparity in the electricity tariff between the industrial and the domestic consumers.
- After this hike, the electricity board will start making profits.
- Domestic consumers consume more electricity than the industrial consumers, assuming that at the beginning tariffs for both sets of consumers is the same.

Question not answered

The correct option is "Domestic consumers consume more electricity than the industrial consumers, assuming that at the beginning tariffs for both sets of consumers is the same. "

Score:- 1

48 of 100

114 TISSNET_Jan2017_Logical Reasoning_M

LOGICAL REASONING

The letters P, Q, R, S, and T each stands for one of 1, 2, 3, 4, and 5 but not necessarily in that order. P is odd, Q is neither 4 nor 5, R is 1, S is either 4 or 5, T is neither 2, 3 nor 4. The correct order of the digits (according to the correct order of the English alphabet) is:-

- 52143
- 54123

34125

32145

Question not answered
The correct option is " 32145"

Score:- 1

49 of 100
115 TISSNET_Jan2017_Logical Reasoning_M
LOGICAL REASONING

There are five friends F1, F2, F3, F4 and F5. F1 and F4 are unmarried ladies and do not take part in any game. None of the ladies play chess or tennis. There is a married couple in which F5 is the husband. Out of the five friends, one is a tennis player and one is a chess player. F2 is the brother of F3 and is neither a chess, nor a badminton player. Who is the chess player?

F5

F1

F2

F3

Question not answered
The correct option is " F5"

Score:- 1

50 of 100
116 TISSNET_Jan2017_Logical Reasoning_M
LOGICAL REASONING

Dr. Bappa has five gold rings, each having a different weight. Ring R1 is weighing twice as much as Ring R2. Ring R2 is weighing four and half times as much as Ring R3. Ring R3 is weighing half as much as Ring R4. Ring R4 is weighing half as much as Ring R5. Ring R5 is weighing less than Ring R1 but more than Ring R3. Which of the following represents the descending order of weights of the rings?

R1 R2 R3 R4 R5

R1 R2 R4 R5 R3

R1 R2 R5 R4 R3

R1 R5 R4 R3 R2

Question not answered
The correct option is " R1 R2 R5 R4 R3"

Score:- 1

51 of 100
117 TISSNET_Jan2017_Logical Reasoning_M
LOGICAL REASONING

Complete the series: 7, 10, 19, 46, 127, _____.

367

363

352

370

Question not answered

The correct option is "370"

Score:- 1

52 of 100

118 TISSNET_Jan2017_Logical Reasoning_M

LOGICAL REASONING

Complete the following series: 2, 10, 30, ____, 130.

73

68

70

60

Question not answered

The correct option is " 68"

Score:- 1

53 of 100

119 TISSNET_Jan2017_Logical Reasoning_M

LOGICAL REASONING

Complete the following series:-

A, DE, IJK, _____.

LMNO

PQRS

MNOP

NOPQ

Question not answered

The correct option is " PQRS"

Score:- 1

54 of 100

120 TISSNET_Jan2017_Logical Reasoning_M

LOGICAL REASONING

What is the value of 3 * 5 * 4 ?

40

50

58

45

Question not answered

The correct option is " 50"

Score:- 1

55 of 100
121 TISSNET_Jan2017_Logical Reasoning_M
LOGICAL REASONING

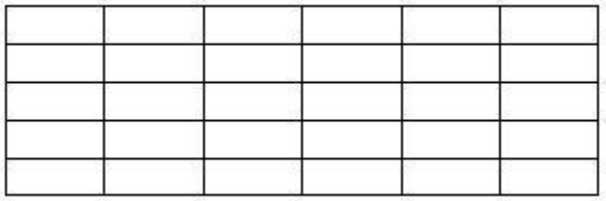

How many rectangles are there in the following figure? (Squares are also rectangles)

- 245
- 315
- 170
- 305

Question not answered
The correct option is " 315"

Score:- 1

56 of 100
100 TISSNET_Jan2017_Math and Arithmetic_E
MATHEMATICS

What is the average of the first 7 prime numbers?

- 10.71
- 6
- 8.28
- 8.58

Question not answered
The correct option is " 8.28"

Score:- 1

57 of 100
101 TISSNET_Jan2017_Math and Arithmetic_E
MATHEMATICS

Laika notices a right angled triangle and observes that one acute angle is half the size of the other one. In this case, the smallest angle would be:-

- 30°
- 15°
- 10°
- 25°

Question not answered

The correct option is " 30°"

Score:- 1

58 of 100

102 TISSNET_Jan2017_Math and Arithmetic_M

MATHEMATICS

Anand sells a laptop on discount of 8% on the marked price and still makes a profit of 25%. How much did the laptop costs him, if the marked price is ₹40,000?

- ₹29,000
- ₹30,400
- ₹29,440
- ₹29,540

Question not answered

The correct option is " ₹29,440"

Score:- 1

59 of 100

103 TISSNET_Jan2017_Math and Arithmetic_M

MATHEMATICS

The average marks scored by Amit, Bimal and Candy in an examination is 84. If marks of Dorothy are now added, the average marks of the 4 students becomes 80. Ellora's score is 3 more than Dorothy. If Ellora's marks replace Amit's marks, than the average marks scored by Bimal, Candy, Dorothy and Ellora is 79. What is the score of Amit?

- 71
- 75
- 68
- 77

Question not answered

The correct option is " 75"

Score:- 1

60 of 100

104 TISSNET_Jan2017_Math and Arithmetic_M

MATHEMATICS

ABC is an isosceles triangle with AB = AC. The vertex angle A measures eight times the measure of a base angle. AD is the angle bisector of vertex angle A. What is the measure of the angle BAD?

- 144°
- 81°
- 72°
- 42°

Question not answered

The correct option is " 72°"

Score:- 1

61 of 100

105 TISSNET_Jan2017_Math and Arithmetic_M

MATHEMATICS

Atmaram distributed his property worth ₹78,00,000 among his three sons Ramdayal, Shyam and Krishna, such that the share of Ramdayal is $3/4^{th}$ the share of Shyam and share of Shyam is $2/3^{rd}$ of the share of Krishna. What is the difference between the amount received by Shyam and Krishna?

- ₹12,00,000
- ₹10,00,000
- ₹15,50,000
- ₹12,50,000

Question not answered

The correct option is " ₹12,00,000"

Score:- 1

62 of 100

106 TISSNET_Jan2017_Math and Arithmetic_M

MATHEMATICS

X is a number such that 65% of X is more than its 36% by 2900. What is 122% of the number X?

- 10000
- 11000
- 13420
- 12200

Question not answered

The correct option is " 12200"

Score:- 1

63 of 100

122 TISSNET_Jan2017_Data Interpretation_E

DATA INTERPRETATION

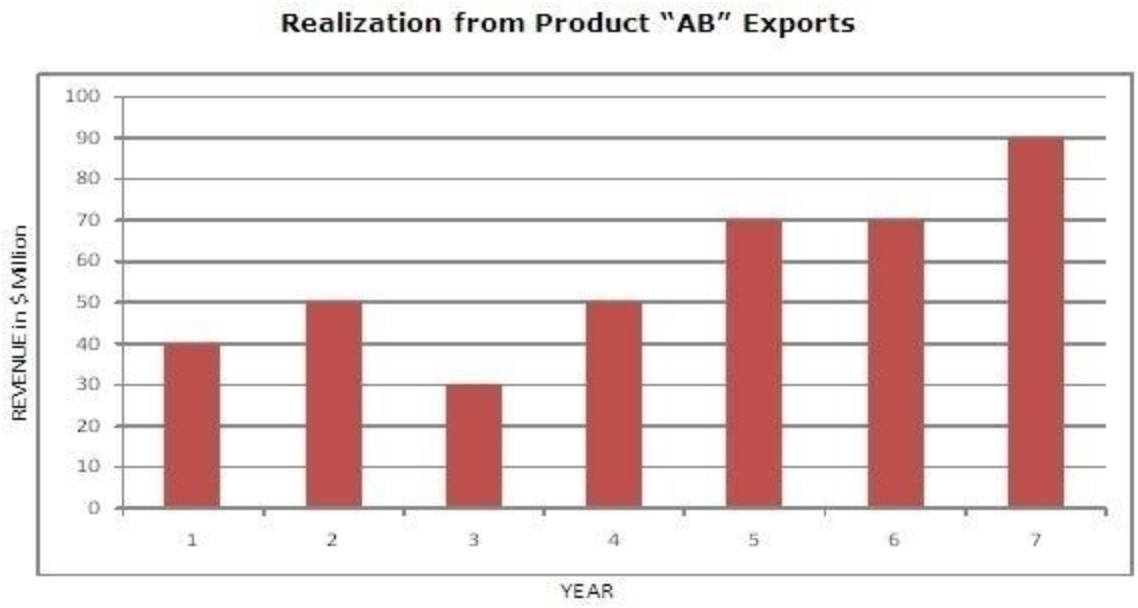

The bar-diagram given below shows the realization from exports of Product "AB", in $ (Million) during different years from Year 1 to Year 7:-

What is the ratio of the absolute difference in exports in the year 3 & year 7 and year 2 & year 6?

- 2 : 5
- 1 : 4
- 3 : 1
- 5 : 3

Question not answered
The correct option is " 3 : 1"

Score:- 1

64 of 100

123 TISSNET_Jan2017_Data Interpretation_E

DATA INTERPRETATION

Read the following case and answer the following question.

Mr. Krishna has recently acquired four companies namely K - Tea, Kun - Tea, Sun-Tree and Ruk-Money. When the results of the companies for the year 2015-16 were placed before him, he found a few interesting things about them. While the total expenses of Sun-Tree were 5 times its profits, sales of Ruk-Money were three times its profits.While the profits of Sun-Tree and Ruk-Money were same, the sales of Sun-Tree were the same as those of Kun-Tea, profits of K-Tea were 10% of its sales, where as the profits of Kun-Tea were 20% of its sales. The total expenses of Sun-Tree were ₹100,000. The total expenses of K-Tea were 10% less than those of Sun-Tree. (Profits are defined as the difference between sales and total expenditure)

Q) What is the ratio of Expenses of Sun-Tree and Ruk-Money during the financial year 2015-16?

- 2 : 1
- 4 : 3
- 5 : 2

3 : 1

Question not answered

The correct option is " 5 : 2"

Score:- 1

65 of 100

124 TISSNET_Jan2017_Data Interpretation_M

DATA INTERPRETATION

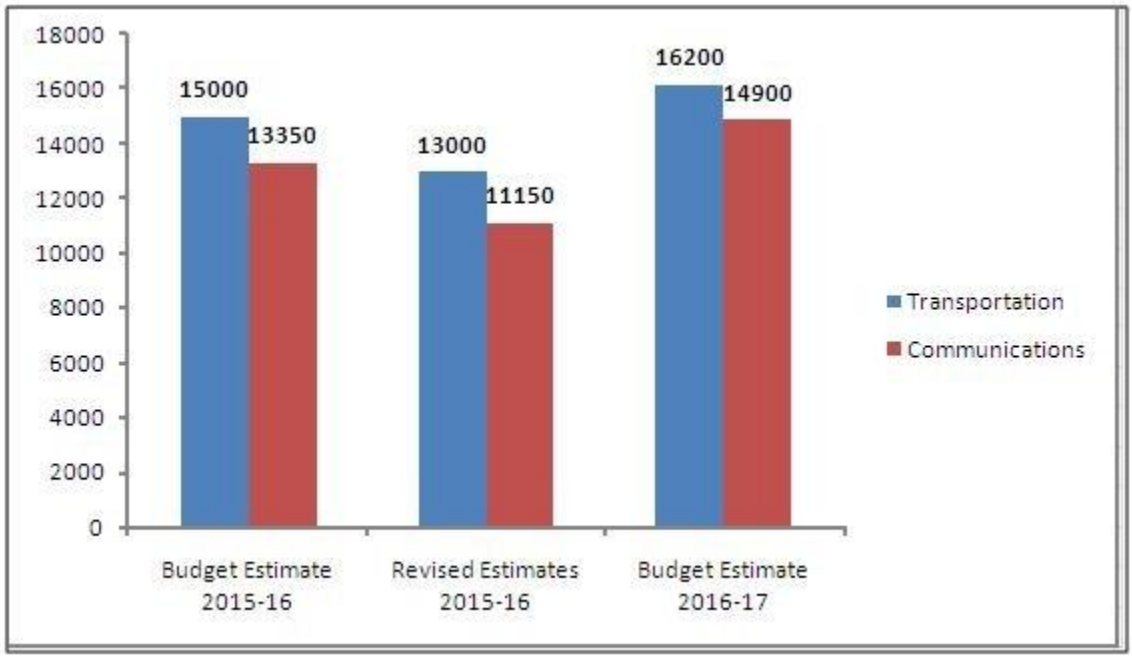

Refer to the following bar diagram, which shows the plan outlay for Transportations and Communication expenses of a particular country ABC. Figures are in INR Billion.

Total revised estimates were less than budgeted estimates of 2015-16 for transportation and communication taken together by approximately _____.

15%

10%

20%

18%

Question not answered

The correct option is " 15%"

Score:- 1

66 of 100

125 TISSNET_Jan2017_Data Interpretation_M

DATA INTERPRETATION

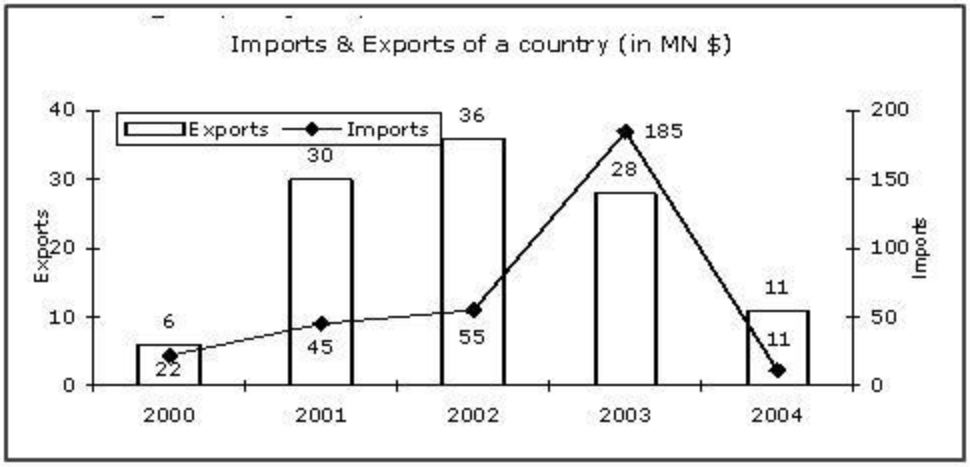

Study the following graph carefully and answer the questions that follow.

For how many years, the value of exports in that particular year is higher than the average value of exports for the years given, i.e. from 2000 to 2004?

- 1
- 2
- 3
- 4

Question not answered
The correct option is " 3"

Score:- 1

67 of 100

126 TISSNET_Jan2017_Data Interpretation_M

DATA INTERPRETATION

Read the following table and answer question that follow:-

Accounting Information of Two Brands of Company ABL
(All figures in ₹ 00)

	Brand Big			Brand Boss		
	2014	2015	2016	2014	2015	2016
Sales Revenue	3018	3137	3298	2000	2210	2420
Total Expenditure	2628	2708	2856	1703	1850	2025
Debenture Interest	312	312	330	67	66	65
Depreciation on Assets	204	193	172	48	65	62
Net Profits	16	- 10	16	198	220	240

What is the compounded annual growth rate of sales revenue of Brand Boss over the years from 2014 to 2016?

- 11%
- 10%
- 12%

9.5%

Question not answered

The correct option is " 10%"

Score:- 1

68 of 100

127 TISSNET_Jan2017_Data Interpretation_M

DATA INTERPRETATION

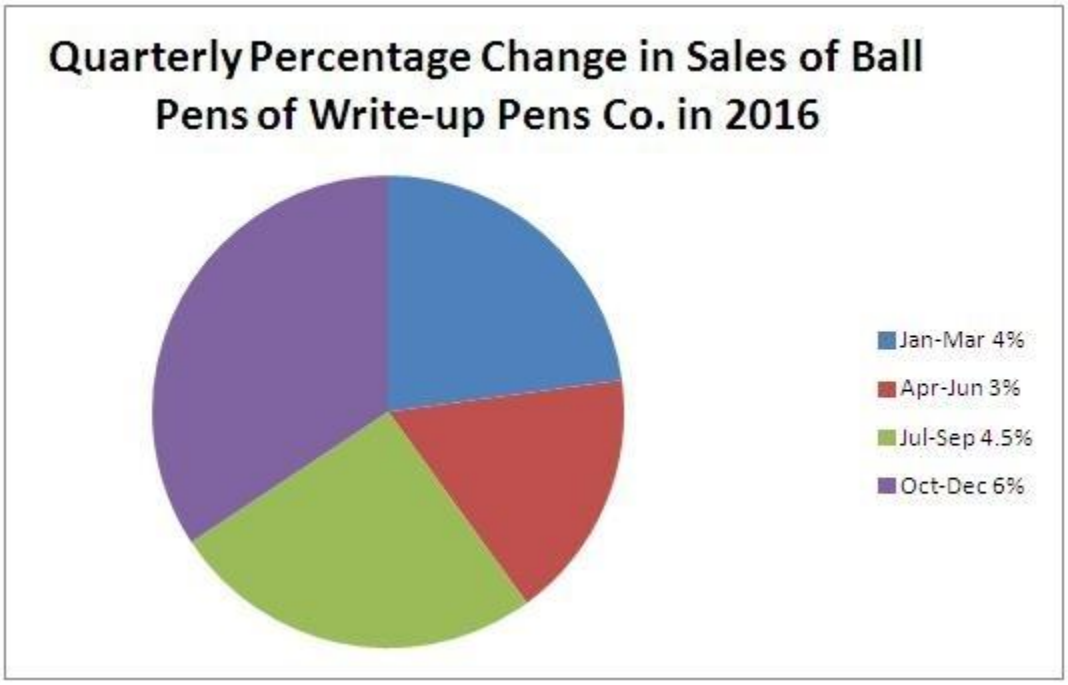

Given below is the chart showing the Percentage Quarterly change in the Sales of Ball pens manufactured by Write-up Pens Company in the year 2015.

If the Company had sold a total of 10000 Ball pens during the period of 1st October, 2015 to 31st December, 2015, then it would have sold how many ball pens by 30th June, 2016?

10400

10700

10720

10712

Question not answered

The correct option is "10712"

Score:- 1

69 of 100

128 TISSNET_Jan2017_Data Interpretation_M

DATA INTERPRETATION

Read the following table and answer question that follow:-

Accounting Information of Two Companies
(All figures in INR ₹00)

	Company A		Company X	
	2015	2016	2015	2016
Sales	603.6	627.4	389.8	442.0
Expenditure	525.6	541.6	330.4	370.0
Interest	62.4	62.4	13.4	13.2
Depreciation	40.8	38.6	9.6	13.0
Net Profits	3.2	- 2	39.6	44.0

What is the approximate ratio of Interest and Depreciation expenses for the company A and those of company X for both the years combined?

- 7 : 3
- 5 : 2
- 3 : 1
- 4 : 1

Question not answered
The correct option is " 4 : 1"

Score:- 1

70 of 100

129 TISSNET_Jan2017_Data Interpretation_M

DATA INTERPRETATION

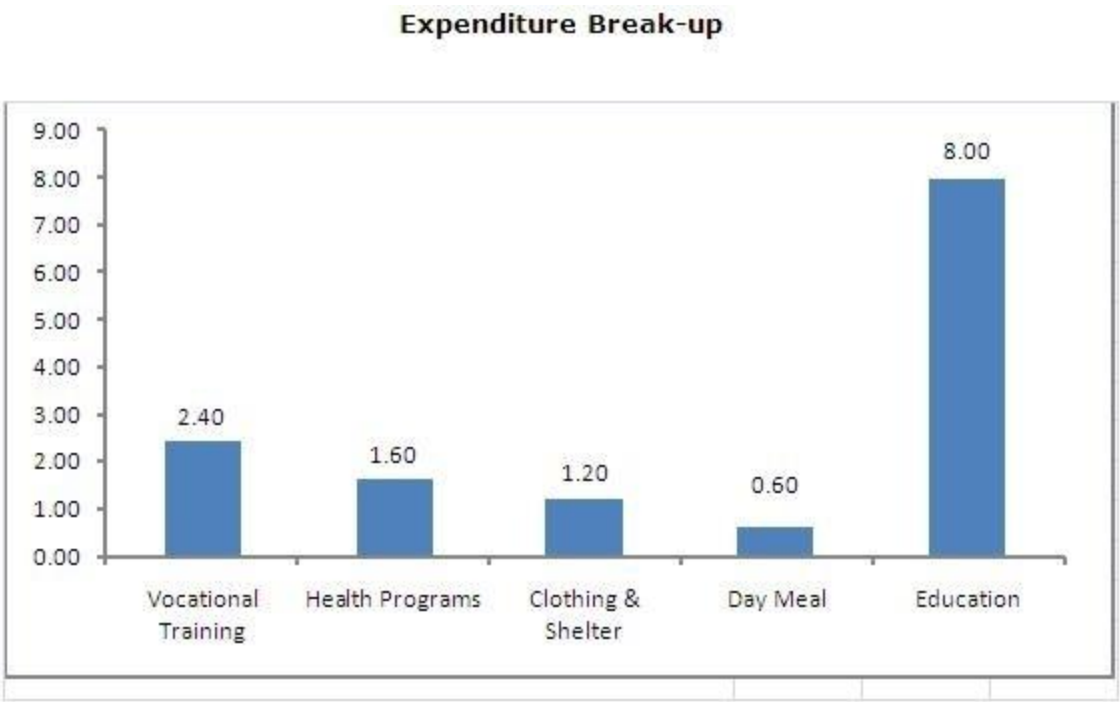

Karmasthali is an NGO operating for the benefits of the girl child and spends ₹13.8 Crores on orphan girl children. The expenditure break-up is given below in a bar chart. Read the given bar chart and answer the questions that follow:-

By how many percentage points is the expenditure on vocational training and health programs, more than the expenditure on clothing & shelter and day meal?

- 134.44%
- 88.88%
- 122.22%
- 22.22%

Question not answered
The correct option is " 122.22%"

Score:- 1

71 of 100
101 TISSNET_Jan2017_EP_VA_E
VERBAL ABILITY

Complete the analogy:-

Enthusiasm: Enthuse ::Excitement: _____

- Exciting
- Excitable
- Excited
- Excite

Question not answered
The correct option is " Excite"Score:- 1

72 of 100
115 TISSNET_Jan2017_EP_VA_E

VERBAL ABILITY

Replace the phrase in bold with the correct option given below.

I am **looking up** my keys but I am unable to find them.

- looking into
- looking for
- looking after
- no correction

Question not answered
The correct option is " looking for"Score:- 1

73 of 100
117 TISSNET_Jan2017_EP_VA_E
VERBAL ABILITY

Fill in the blank.

A country that constitutionally ensures equal rights for all citizens is called _____.

- an autocracy
- a theocracy
- a democracy
- a dictatorship

Question not answered
The correct option is " a democracy"Score:- 1

74 of 100
120 TISSNET_Jan2017_EP_VA_E
VERBAL ABILITY

Replace the phrase in bold with the correct option given below.

There are very few **people in the world that doesn't** like ice cream.

- people whom don't
- people who don't
- people which don't
- No correction

Question not answered
The correct option is " people who don't"Score:- 1

75 of 100
122 TISSNET_Jan2017_EP_VA_E
VERBAL ABILITY

Fill in the blank and complete the idiom.

Aman: how do you solve this puzzle?
Bhumika: I don't know. Your _____ is as good as mine.

- Aim

- Goal
- Knowledge
- Guess

Question not answered
The correct option is " Guess"Score:- 1

76 of 100
100 TISSNET_Jan2017_EP_VA_M
VERBAL ABILITY

What is the antonym of Precarious?

- Dubious
- Equivocal
- Secure
- Dicey

Question not answered
The correct option is " Secure"Score:- 1

77 of 100
102 TISSNET_Jan2017_EP_VA_M
VERBAL ABILITY

Complete the analogy:-

Chase: Pursue :: Bewilder: _____

- Enlighten
- Perplex
- Orient
- Clarify

Question not answered
The correct option is " Perplex"Score:- 1

78 of 100
103 TISSNET_Jan2017_EP_VA_M
VERBAL ABILITY

Find the odd word out.

Editor, Columnist, Reporter, Playwright

- Playwright
- Reporter
- Columnist
- Editor

Question not answered
The correct option is " Playwright"Score:- 1

79 of 100
104 TISSNET_Jan2017_EP_VA_M

VERBAL ABILITY

Find the odd word out.

Tsunami, Earthquake, Flood, Famine

- Tsunami
- Famine
- Earthquake
- Flood

Question not answered
The correct option is " Famine"Score:- 1

80 of 100

105 TISSNET_Jan2017_EP_VA_M
VERBAL ABILITY

Find the odd word out.

Friendly, Pompous, Affable, Pleasant

- Friendly
- Pompous
- Pleasant
- Affable

Question not answered
The correct option is " Pompous"Score:- 1

81 of 100

106 TISSNET_Jan2017_EP_VA_M
VERBAL ABILITY

Substitute the phrase in bold with a word given below.

A person who knows and speaks several languages fluently can converse easily with people from various countries.

- A polymath
- A translator
- A polyglot
- An interpreter

Question not answered
The correct option is " A polyglot"Score:- 1

82 of 100

107 TISSNET_Jan2017_EP_VA_M
VERBAL ABILITY

Replace the phrase in bold with the correct option given below.

No sooner **do the bell ring** than the students ran out of their classes.

- Did the bell ring

- Did the bell rang
- No correction
- Do the bell rang

Question not answered
The correct option is " Did the bell ring"Score:- 1

83 of 100
108 TISSNET_Jan2017_EP_VA_M
VERBAL ABILITY

Substitute the phrase in bold with a word given below.

Usually, no one gives a job to **someone who runs away from the law**.

- A delinquent
- A juvenile
- An exile
- A fugitive

Question not answered
The correct option is " A fugitive"Score:- 1

84 of 100
109 TISSNET_Jan2017_EP_VA_M
VERBAL ABILITY

Fill in the blank and complete the idiom.

He may look unreliable, but let's give him the job. You cannot judge a book by its _____.

- title
- pages
- print
- cover

Question not answered
The correct option is " cover"Score:- 1

85 of 100
110 TISSNET_Jan2017_EP_VA_M
VERBAL ABILITY

Complete the analogy.

Dirty: Filthy :: Silly: _____

- Mundane
- Frivolous
- Dull
- Infuriating

Question not answered
The correct option is " Frivolous"Score:- 1

86 of 100
111 TISSNET_Jan2017_EP_VA_M
VERBAL ABILITY

Fill in the blank and complete the idiom.

He has changed a lot. He is a _____ cry from what he was two years ago.

- Far
- Short
- Long
- Distant

Question not answered
The correct option is " Far"Score:- 1

87 of 100
112 TISSNET_Jan2017_EP_VA_M
VERBAL ABILITY

The following sentence is split in three parts and each one is labelled (A), (B), and (C). Read the sentence to find out whether there is an error in any part.

He is waiting (A) for you since (B) 10 o' clock. (C)

- He is waiting
- for you since
- 10 o'clock
- No error

Question not answered
The correct option is " He is waiting"Score:- 1

88 of 100
113 TISSNET_Jan2017_EP_VA_M
VERBAL ABILITY

The following sentence is split in three parts and each one is labelled (A), (B), and (C). Read the sentence to find out whether there is an error in any part.

Me and my sister (A) went to the new mall (B) for shopping. (C)

- Me and my sister
- went to the new mall
- for shopping
- No error

Question not answered
The correct option is " Me and my sister"Score:- 1

89 of 100
114 TISSNET_Jan2017_EP_VA_M
VERBAL ABILITY

The following sentence is split in three parts and each one is labelled (A), (B), and (C). Read the

sentence to find out whether there is an error in any part.

Industrialisation has severely effected (A) the environment and triggered (B) global warming. (C)

- Industrialisation has severely effected
- the environment and triggered
- global warming
- No error

Question not answered
The correct option is " Industrialisation has severely effected"Score:- 1

90 of 100
116 TISSNET_Jan2017_EP_VA_M
VERBAL ABILITY

Fill in the blank.

He was arrested for marrying multiple times, and so he was charged with _____.

- bigamy
- polygamy
- endogamy
- monogamy

Question not answered
The correct option is " polygamy"Score:- 1

91 of 100
118 TISSNET_Jan2017_EP_VA_M
VERBAL ABILITY

Fill in the blank and complete the idiom.

They had successfully hidden the news of their marriage from everyone. With the date approaching, it was time to let the _____ out of the bag.

- cat
- cards
- toy
- dog

Question not answered
The correct option is " cat"Score:- 1

92 of 100
119 TISSNET_Jan2017_EP_VA_M
VERBAL ABILITY

Fill in the blank.

A research student is expected to _____sources in her thesis.

- cite
- sight

site

cight

Question not answered

The correct option is "cite"Score:- 1

93 of 100

121 TISSNET_Jan2017_EP_VA_M

VERBAL ABILITY

What is the antonym of trivial?

Pertinent

Paltry

Trite

Petty

Question not answered

The correct option is " Pertinent "Score:- 1

94 of 100

123 TISSNET_Jan2017_EP_VA_M

VERBAL ABILITY

Fill in the blank.

A **doctor who takes care of newborn infants** is called _____.

a urologist

An epidemiologist

a neonatologist

a paediatrician

Question not answered

The correct option is " a neonatologist"Score:- 1

95 of 100

124 TISSNET_Jan2017_EP_VA_M

VERBAL ABILITY

Complete the analogy.

::: Encourage: Discourage:: Pacify:_____

Gruff

Provoke

Cut

Spoil

Question not answered

The correct option is " Provoke"Score:- 1

96 of 100

125 TISSNET_Jan2017_EP_RC_E

READING COMPREHENSION

Nutrition for injured athletes

Poor nutrition can lead to conditions that increase the risk of injury. But injuries are often an unavoidable aspect when participating in any physical activity. An injury can be particularly distressing for the eating-disordered athlete. Psychological support is important. No change in diet is necessary when a quick recovery is expected.
There is a need in modification of food intake when an injury limits activity for less than a week. The need to reduce food intake is necessary to meet lower energy needs, if recovery is expected to take longer than a week. Long-term recovery may require an absolute reduced diet.
Surgical trauma, fever, or infection requires dietary changes. In these cases, protein intake should be increased during the early stages of recovery, because proteins repair damaged tissues.
Protein is important for immune function. If a slow recovery is expected, the injury might cause significant emotional stress. Fear, anxiety, and anger are all typical reactions to injury. These emotions can increase the secretion of epinephrine (adrenaline) from the adrenal gland. This in turn can cause a series of metabolic changes that result in increased loss of nitrogen (protein) through the urine.
In general, the importance of psychological support for injured athletes varies depending on length of recovery and injury severity. Anxiety about the injury might lead to increased food cravings, more free time and less structure in the daily routine can lead to boredom and increases opportunities to eat more and it may result in weight gain. Some injured athletes simply do not adjust their energy needs and continue to follow their typical training diet.

Nutritional need while travelling

Maintaining good nutritional practices while travelling to and from events may affect an athlete's health and athletic success.
A slightly lower carbohydrate and higher protein intake for strength athletes (40-48% carbohydrate, 20-26% protein, and 34% fat),stress the importance of eating natural and whole foods.
Sports nutrition experts recommend that athletes should have multiple small meals per day (five or six feedings). Travelling with snacks helps to ensure that caloric needs are being met, despite unpredictable travel delays. Fresh vegetables and fruits, fruit smoothies, energy bars, nuts, bagels, and raisins are suggested to carry while travelling.

Q) Which of the following leads to higher risk of injury?

- Eating disorders
- Excessive travelling
- Physical activity
- Poor nutrition

Question not answered
The correct option is " Poor nutrition"Score:- 1

97 of 100

126 TISSNET_Jan2017_EP_RC_M
READING COMPREHENSION

Nutrition for injured athletes

Poor nutrition can lead to conditions that increase the risk of injury. But injuries are often an unavoidable aspect when participating in any physical activity. An injury can be particularly distressing for the eating-disordered athlete. Psychological support is important. No change in diet is necessary when a quick recovery is expected.
There is a need in modification of food intake when an injury limits activity for less than a week. The need to reduce food intake is necessary to meet lower energy needs, if recovery is expected to take longer than a week. Long-term recovery may require an absolute reduced diet.
Surgical trauma, fever, or infection requires dietary changes. In these cases, protein intake should be

increased during the early stages of recovery, because proteins repair damaged tissues.
Protein is important for immune function. If a slow recovery is expected, the injury might cause significant emotional stress. Fear, anxiety, and anger are all typical reactions to injury. These emotions can increase the secretion of epinephrine (adrenaline) from the adrenal gland. This in turn can cause a series of metabolic changes that result in increased loss of nitrogen (protein) through the urine.
In general, the importance of psychological support for injured athletes varies depending on length of recovery and injury severity. Anxiety about the injury might lead to increased food cravings, more free time and less structure in the daily routine can lead to boredom and increases opportunities to eat more and it may result in weight gain. Some injured athletes simply do not adjust their energy needs and continue to follow their typical training diet.

Nutritional need while travelling

Maintaining good nutritional practices while travelling to and from events may affect an athlete's health and athletic success.
A slightly lower carbohydrate and higher protein intake for strength athletes (40-48% carbohydrate, 20-26% protein, and 34% fat),stress the importance of eating natural and whole foods.
Sports nutrition experts recommend that athletes should have multiple small meals per day (five or six feedings). Travelling with snacks helps to ensure that caloric needs are being met, despite unpredictable travel delays. Fresh vegetables and fruits, fruit smoothies, energy bars, nuts, bagels, and raisins are suggested to carry while travelling.

Q) Which factor influences the need for a change in diet in the recovery process the most?

- Presence or absence of psychological support
- Excessive travelling
- Time required for recovery
- Type of injury

Question not answered
The correct option is " Time required for recovery"Score:- 1

98 of 100

127 TISSNET_Jan2017_EP_RC_M
READING COMPREHENSION

Nutrition for injured athletes

Poor nutrition can lead to conditions that increase the risk of injury. But injuries are often an unavoidable aspect when participating in any physical activity. An injury can be particularly distressing for the eating-disordered athlete. Psychological support is important. No change in diet is necessary when a quick recovery is expected.
There is a need in modification of food intake when an injury limits activity for less than a week. The need to reduce food intake is necessary to meet lower energy needs, if recovery is expected to take longer than a week. Long-term recovery may require an absolute reduced diet.
Surgical trauma, fever, or infection requires dietary changes. In these cases, protein intake should be increased during the early stages of recovery, because proteins repair damaged tissues.
Protein is important for immune function. If a slow recovery is expected, the injury might cause significant emotional stress. Fear, anxiety, and anger are all typical reactions to injury. These emotions can increase the secretion of epinephrine (adrenaline) from the adrenal gland. This in turn can cause a series of metabolic changes that result in increased loss of nitrogen (protein) through the urine.
In general, the importance of psychological support for injured athletes varies depending on length of recovery and injury severity. Anxiety about the injury might lead to increased food cravings, more free time and less structure in the daily routine can lead to boredom and increases opportunities to eat more and it may result in weight gain. Some injured athletes simply do not adjust their energy needs and continue to follow their typical training diet.

Nutritional need while travelling

Maintaining good nutritional practices while travelling to and from events may affect an athlete's health and athletic success.
A slightly lower carbohydrate and higher protein intake for strength athletes (40-48% carbohydrate, 20-26% protein, and 34% fat),stress the importance of eating natural and whole foods.
Sports nutrition experts recommend that athletes should have multiple small meals per day (five or six feedings). Travelling with snacks helps to ensure that caloric needs are being met, despite unpredictable travel delays. Fresh vegetables and fruits, fruit smoothies, energy bars, nuts, bagels, and raisins are suggested to carry while travelling.

Q) Why is protein intake important in the recovery process?

- Because protein repairs damaged tissues
- Proteins help in building strength
- Proteins boost immunity
- All of the above

Question not answered
The correct option is " All of the above."Score:- 1

99 of 100

128 TISSNET_Jan2017_EP_RC_M
READING COMPREHENSION

Nutrition for injured athletes

Poor nutrition can lead to conditions that increase the risk of injury. But injuries are often an unavoidable aspect when participating in any physical activity. An injury can be particularly distressing for the eating-disordered athlete. Psychological support is important. No change in diet is necessary when a quick recovery is expected.
There is a need in modification of food intake when an injury limits activity for less than a week. The need to reduce food intake is necessary to meet lower energy needs, if recovery is expected to take longer than a week. Long-term recovery may require an absolute reduced diet.
Surgical trauma, fever, or infection requires dietary changes. In these cases, protein intake should be increased during the early stages of recovery, because proteins repair damaged tissues.
Protein is important for immune function. If a slow recovery is expected, the injury might cause significant emotional stress. Fear, anxiety, and anger are all typical reactions to injury. These emotions can increase the secretion of epinephrine (adrenaline) from the adrenal gland. This in turn can cause a series of metabolic changes that result in increased loss of nitrogen (protein) through the urine.
In general, the importance of psychological support for injured athletes varies depending on length of recovery and injury severity. Anxiety about the injury might lead to increased food cravings, more free time and less structure in the daily routine can lead to boredom and increases opportunities to eat more and it may result in weight gain. Some injured athletes simply do not adjust their energy needs and continue to follow their typical training diet.

Nutritional need while travelling

Maintaining good nutritional practices while travelling to and from events may affect an athlete's health and athletic success.
A slightly lower carbohydrate and higher protein intake for strength athletes (40-48% carbohydrate, 20-26% protein, and 34% fat),stress the importance of eating natural and whole foods.
Sports nutrition experts recommend that athletes should have multiple small meals per day (five or six feedings). Travelling with snacks helps to ensure that caloric needs are being met, despite unpredictable travel delays. Fresh vegetables and fruits, fruit smoothies, energy bars, nuts, bagels, and raisins are

suggested to carry while travelling.

Q) Which of the following can be the reasons for weight gain?

- Sticking to typical training diet
- Anxiety
- Physical stress
- None of the above

Question not answered

The correct option is " Anxiety"Score:- 1

100 of 100

129 TISSNET_Jan2017_EP_RC_M

READING COMPREHENSION

Nutrition for injured athletes

Poor nutrition can lead to conditions that increase the risk of injury. But injuries are often an unavoidable aspect when participating in any physical activity. An injury can be particularly distressing for the eating-disordered athlete. Psychological support is important. No change in diet is necessary when a quick recovery is expected.

There is a need in modification of food intake when an injury limits activity for less than a week. The need to reduce food intake is necessary to meet lower energy needs, if recovery is expected to take longer than a week. Long-term recovery may require an absolute reduced diet.

Surgical trauma, fever, or infection requires dietary changes. In these cases, protein intake should be increased during the early stages of recovery, because proteins repair damaged tissues.

Protein is important for immune function. If a slow recovery is expected, the injury might cause significant emotional stress. Fear, anxiety, and anger are all typical reactions to injury. These emotions can increase the secretion of epinephrine (adrenaline) from the adrenal gland. This in turn can cause a series of metabolic changes that result in increased loss of nitrogen (protein) through the urine.

In general, the importance of psychological support for injured athletes varies depending on length of recovery and injury severity. Anxiety about the injury might lead to increased food cravings, more free time and less structure in the daily routine can lead to boredom and increases opportunities to eat more and it may result in weight gain. Some injured athletes simply do not adjust their energy needs and continue to follow their typical training diet.

Nutritional need while travelling

Maintaining good nutritional practices while travelling to and from events may affect an athlete's health and athletic success.

A slightly lower carbohydrate and higher protein intake for strength athletes (40-48% carbohydrate, 20-26% protein, and 34% fat),stress the importance of eating natural and whole foods.

Sports nutrition experts recommend that athletes should have multiple small meals per day (five or six feedings). Travelling with snacks helps to ensure that caloric needs are being met, despite unpredictable travel delays. Fresh vegetables and fruits, fruit smoothies, energy bars, nuts, bagels, and raisins are suggested to carry while travelling.

Q) Why, according to the author, is it crucial for athletes to maintain their nutrition while travelling?

- It ensures their caloric needs are met
- It reduces stress
- It ensures faster recovery from injuries
- It reduces the risk of injury

Question not answered

The correct option is " It ensures their caloric needs are met"Score:- 1

Continue