UPSC PORTAL

UPSCPORTAL.COM

Presents

SBI Bank PO Guide Free E-Book

TABLE OF CONTENTS

4 SBI Bank PO Recruitment Notifications
- » ADVERTISEMENT NO. CRPD/PO/ 2011-12/01
- » ADVERTISEMENT NO. CRPD/PO/AB/2011-12/02

4 Sample Questions From Following Topics:
- » English Comprehension
- » General Awareness
- » Numerical Ability
- » Reasoning
- » Computer
- » Marketing

4 SBI PO Previous Year Solved Paper - (Held on: 18-04-10)
- » 200 Solved Questions

4 Suggested Reading

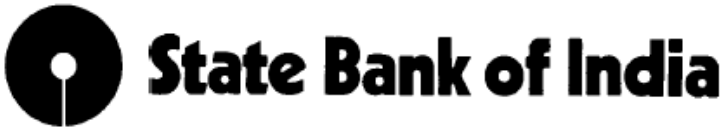

ADVERTISEMENT NO. CRPD/PO/ 2011-12/01

RECRUITMENT OF PROBATIONARY OFFICERS IN STATE BANK OF INDIA

IMPORTANT DATES:

- **DATE OF WRITTEN EXAMINATION : 24.07.2011 (SUNDAY)**
- **ON-LINE REGISTRATION WILL START FROM : 18.05.2011**
- **LAST DATE FOR REGISTRATION OF ON-LINE APPLICATIONS : 09.06.2011**

Applications are invited from eligible Indian Citizens for appointment as Probationary Officers (POs) in State Bank of India. Candidates selected are liable to be posted any here in India.

NUMBER OF VACANCIES :

POST	VACANCIES					VACANCIES (PWD)		
	SC	ST	OBC	GEN	TOTAL	VH	OH	TOTAL
Probationary Officers	150	75	270	505	1000	15	15	30

ELIGIBLITY CRITERIA : (AS ON 01/05/2011)

(A) Essential Academic Qualifications : Graduation in any discipline from a recognised College / University

(B) Age Limit : As on 01.05.2011

Not below 21 years and not above 30 years as on 01.05.2011 i.e candidates must have been born not earlier than 02.05.1981 and not later than 01.05.1990 (both days inclusive)

SELECTION PROCEDURE :

Phase- I :

- Written Examination
- Combined Duration 3 Hrs.
- (Combined Objective & Descriptive Type Tests)
- [Max marks-250 (combined)]

The duration of objective type test will be 2 hours, Max. marks 200 and will consist of :

i) Test of English Language (Grammer, Vocabulary, Comprehension etc.)

ii) Test of General Awareness, Marketing & Computers
iii)Test of Data Analysis & Interpretation
iv) Test of Reasoning (High Level)
The duration of Descriptive type test will be 1 hour, Max. marks-50 and the test will be of "Test of English Language (Comprehension, short precis, letter writing & essay)"
Descriptive test paper of only those candidates will be evaluated who are adequately high in percentile ranking in each of all the four objective tests and have scored overall aggregate 40% and above in case of General category and aggregate 35% and above in case SC/ST/OBC/PWD category. The qualifying marks for descriptive test will also be overall aggregate 40% for General category and overall aggregate 35% for SC/ ST/OBC/PWD. The merit list of written examination will be based on the aggregate of the marks obtained by the candidates in Objective and Descriptive tests.

Phase-II :
⊔Group Discussion & Interview :
⊔Max Marks - 50. [GD - 20 Interview - 30]

The aggregate marks of objective test and descriptive test will be arranged in descending order and the candidates who have qualified in both the written examinations will be called for group discussion and interview depending upon the vacancies in each category, subject to maximum of 3 times of the vacancies.

Final Selection:

The marks of group discussion and interview will be put together and the candidates who secure minimum 40% marks (minimum 35% in case of SC/ST/OBC/PWD) in group discussion and interview will be considered for final selection. The candidate will have to pass both in Phase I & II separately. Phase I & Phase II marks will be aggregated and arranged in descending order (category wise) for candidates who have qualified in both the phases separately and depending on the vacancies, selection will be made from the top merit ranked candidates in each category. Results of the candidates who have qualified for Phase I and thereafter the list of candidates finally selected will be available on the Bank's website in addition to publication in Employment News/ Rozgar Samachar.

DATE OF WRITTEN EXAMINATION : **24/07/2011 (SUNDAY)** : The Written Examination will be held at following centres.

Click Below Link For Complete Details:

> http://www.bankpoclerk.com/community/files/SBI-PO-ADVERTISEMENT-NO-CRPD-PO-AB-2011-12-01.pdf

Continue Next Page...

State Bank of India

ADVERTISEMENT NO. CRPD/PO/AB/2011-12/02

CENTRAL RECRUITMENT & PROMOTION DEPARTMENT,
CORPORATE CENTRE, MUMBAI

RECRUITMENT OF PROBATIONARY OFFICERS IN ASSOCIATE BANKS OF STATE BANK OF INDIA

IMPORTANT DATES:

- **WRITTEN EXAMINATION : 07.08.2011 (SUNDAY)**
- **PAYMENT OF FEES : FROM 02.06.2011 TO 23.06.2011**
- **ONLINE REGISTRATION WILL START FROM : 04.06.2011**
- **LAST DATE FOR RECEIPT OF ON-LINE APPLICATIONS : 25.06.2011**

Applications are invited from eligible Indian Citizens for appointment as Probationary Officers (POs) in Associate Banks of State Bank of India. Candidates selected are liable to be posted anywhere in India.

A) VACANCIES : Probationary Officers (POs)

SR. NO.	BANK	VACANCIES					VACANCIES (PWD)		
		SC	ST	OBC	GEN	TOTAL	VH	OH	TOTAL
1	SBBJ	147	90	265	498	1000	12	20	32
2	SBH	213	106	382	715	1416	21	21	42
3	SBM	128	64	228	423	843	12	13	25
4	SBP	180	205	337	606	1328	22	23	45
5	SBT	60	30	108	202	400	6	6	12
	TOTAL	728	495	1320	2444	4987	73	83	156

ELIGIBLITY CRITERIA : (AS ON 01/06/2011)

(A) Essential Academic Qualifications : Graduation in any discipline from a recognised College / University

(B) Age Limit : As on 01.06.2011 Not below 21 years and not above 30 years as on 01.06.2011 i.e candidates must have been born not earlier than 02.06.1981 and not later than 01.06.1990 (both days inclusive)

SELECTION PROCEDURE :

(a) Phase-I -

- **Written Examination**
- **Combined duration 3 Hrs.**
- **(Objective & Descriptive Type Tests**
- **Max. Marks - 250)**

The duration of objective type test will be 2 hours max. marks 200 and will consist of :

i) Test of English Language (Grammer, Vocabulary, Comprehension etc.)

ii) Test of General Awareness, Marketing & Computers
iii) Test of Data Analysis & Interpretation
iv) Test of Reasoning (High Level)

The duration of descriptive type test will be 1 hour max. marks - 50 and the test will be of "Test of English Language (Comprehension, short precis, letter writing & essay)" Descriptive test paper of only those candidates will be evaluated who are adequately high in percentile ranking in each of all the four objective tests and have scored overall aggregate 40% and above in case of General category and aggregate 35% and above in case SC/ST/OBC/PWD category. The qualifying marks for descriptive test will also be overall aggregate 40% for General category and overall aggregate 35% for SC/ST/OBC/ PWD category. The merit list of written examination will be based on the aggregate of the marks obtained by the candidates in objective and descriptive tests.

(b) Phase-II :
⊔Group Discussion & Interview
⊔Max Marks - 50 (GD - 20, Interview - 30)

The aggregate marks of objective and descriptive test will be arranged in descending order and the candidate who have qualified in both the written tests will be called for group discussion and interview depending upon the vacancies in each category, subject to maximum of 3 times of the vacancies.

Final Selection:

The marks of group discussion & interview will be put together and the candidates who secure minimum 40% marks (minimum 35% in case of SC/ST/OBC/PWD) in group discussion and interview will be considered for final selection. The candidates will have to qualify in Phase I and Phase II separately. Marks obtained by the candidates in Written Test out of 250 marks (maximum) are nomalized to 75 and marks obtained in GD/Interview out of 50 are normalized to 25, final merit list is arrived at after totalling the normalized marks as above with an aggregate of 100. The selection will be made from the top merit ranked candidates in each category. Phase I & Phase II marks after normalisation will be aggregated and arranged in descending order (category wise) for candidates who have qualifed in both the phases separetely & depending on the vacancies, selection will be made from the top merit ranked candidates in each catagory. Results of the candidates who have qualified for Phase II and thereafter the list of candidates finally selected will be available on the Banks's website in addition to
publication in Employment News / Rozgar Samachar.

DATE OF WRITTEN EXAMINATION : 07/08/2011 (SUNDAY) : The Written Examination will be held at following centres.

Click Below Link For Complete Details:

>> http://www.bankpoclerk.com/community/files/SBI-PO-ADVERTISEMENT-NO-CRPD-PO-AB-2011-12-02.pdf

Continue Next Page...

Dear Aspirants,

We are providing topicwise Sample Questions for you reference. This will help you to understand the exam pattern.

Best of Luck!!
UPSCPORTAL Team

English Comprehension

1. What is the urgent heed of the world today?
   (1) The establishment of an international economic order.
   (2) The establishment of a world government.
   (3) The creation of a cultural international social order.

1. The sum of three consecutive natural numbers each divisible by 3 is 72. What is the largest among them?
   1. 25 2. 26 3. 27
   4. 30 5. 26
2. 55% of a number is more than one-third of that number by 52. What is two-fifth of that number?
   1. 96 2. 240
   3. 144 4. 142
   5. cannot be determined
3. The digits of a two-digit number are in the ratio of 2 : 3 and the number obtained by interchanging the digits is bigger than the original number by 27. What is the original number?
   1. 63 2. 48 3. 96
   4. 69 5. 66
4. What least number would be subtracted from 427398 so that the remaining number is divisible by 15?
   1. 13 2. 3 3. 16
   4. 11 5. 14
5. If 45% of a number is added to the another number, the first number becomes 135 times of the another number. What is the ratio of these two numbers?
   1. 8 : 7 2. 3 : 2 3. 7 : 8
   4. 2 : 3 5. None of these

Answers

1.(3) 2.(1) 3.(4) 4.(2) 5. (5)

General Awareness

1. Two letters in the word COUPLE have as many letters between them as in the alphabet. The letter which appears first in the alphabet is the answer. If there is no such pair of letters in the work, then mark your answer as X.
   (1) L (2) O (3) P
   (4) X (5) C
2. The position of how many letters in the wordBRAKES remains unchanged when they are arranged in alphabetical order?
   (1) One (2) Two
   (3) Three (4) More than three
   (5) None of these
3. If the letters of the word TRANSFORM are rearranged as they appear in the English alphabet, then the position of how many letters will remain unchanged after such rearrangement?
   (1) None (2) One (3) Two
   (4) Three (5) None of these
4. The positions of how many letters in the word WONDERFUL will remain unchanged when the letters within the word are arranged alphabetically?
   (1) None (2) One (3) Two
   (4) Three (5) More than three
5. If the order of letters of each of the follwoing words is reversed, then which of the following will be the meaningful word? If more than one such word can be formed, mark 'S' as the answer and if no such word can be formed, mark 'X' as the answer. NAIL, PAIL, RAIL, MADAM, REST
   (1) PAIL (2) RAIL (3) MADAM
   (4) S (5) X

Answers

1.(4) 2. (4) 3. (4) 4. (2) 5. (1)

1. Assembly language is–

Numerical Ability

1. The sum of three consecutive natural numbers each divisible by 3 is 72. What is the largest among them?
   1. 25 2. 26 3. 27
   4. 30 5. 26
2. 55% of a number is more than one-third of that number by 52. What is two-fifth of that number?
   1. 96 2. 240
   3. 144 4. 142
   5. cannot be determined
3. The digits of a two-digit number are in the ratio of 2 : 3 and the number obtained by interchanging the digits is bigger than the original number by 27. What is the original number?
   1. 63 2. 48 3. 96
   4. 69 5. 66
4. What least number would be subtracted from 427398 so that the remaining number is divisible by 15?
   1. 13 2. 3 3. 16
   4. 11 5. 14
5. If 45% of a number is added to the another number, the first number becomes 135 times of the another number. What is the ratio of these two numbers?
   1. 8 : 7 2. 3 : 2 3. 7 : 8
   4. 2 : 3 5. None of these

Answers

1.(3) 2.(1) 3.(4) 4.(2) 5.(5)

Reasoning

1. Two letters in the word COUPLE have as many letters between them as in the alphabet. The letter which appears first in the alphabet is the answer. If there is no such pair of letters in the work, then mark your answer as X.
   (1) L (2) O (3) P
   (4) X (5) C
2. The position of how many letters in the wordBRAKES remains unchanged when they are arranged in alphabetical order?
   (1) One (2) Two
   (3) Three (4) More than three
   (5) None of these
3. If the letters of the word TRANSFORM are rearranged as they appear in the English alphabet, then the position of how many letters will remain unchanged after such rearrangement?
   (1) None (2) One (3) Two
   (4) Three (5) None of these
4. The positions of how many letters in the word WONDERFUL will remain unchanged when the letters within the word are arranged alphabetically?
   (1) None (2) One (3) Two
   (4) Three (5) More than three
5. If the order of letters of each of the follwoing words is reversed, then which of the following will be the meaningful word? If more than one such word can be formed, mark 'S' as the answer and if no such word can be formed, mark 'X' as the answer. NAIL, PAIL, RAIL, MADAM, REST
   (1) PAIL (2) RAIL (3) MADAM
   (4) S (5) X

Answers

1.(4) 2.(4) 3.(4) 4.(2) 5.(1)

Computer

1. Assembly language is–
   1. Low-level programming language
   2. High level programming language
   3. Machine language
   4. All of the above 5. None of these
2. In Assembly language–
   1. Mnemonics are used to code operations

2. Alphanumeric symbols are used for addresses
3. Language lies between high-level language and machine
4. All of the above
5. None of these

3. The following computer's memory is characterized by low cost per bit stored–
1. Primary 2. Secondary
3. Hard disk 4. All of the above
5. None of these

4. The following is true for Auxiliary Storage–
1. It has an operating speed far slower than that of the primary storage.
2. It has an operating speed faster than that of the primary storage.
3. It has an operating speed equivalent than that of the primary storage.
4. All of the above 5. None of these

5. Following is true for Bandwidth–
1. The narrow the bandwidth of a communications system the less data it can transmit in a given period of time.
2. The narrow then bandwidth of a communications system the more data it can transmit in a given period of time.
3. The wider the bandwidth of a communications system the less data it can transmit in a given period of time.
4. All of the above 5. None is true

Answers

1. (1) 2. (4) 3. (2) 4. (1) 5. (1)

Marketing

1. Bancassurance is a relationship between Bank and–
1. Education 2. Insurance Company
3. Employee 4. Customer
5. All of these

2. BIM stands for–
1. Bank Insurance Model
2. Book In Managemen
3. Bank In Money
4. Bank Investment Model
5. All of these

3. Effective Communication is–
1. Good Vocabulary
2. A sine–qua–non for marketing
3. Not required of demand exceeds supply
4. All of these
5. None of these

4. Which is not a part of 7 ps of marketing?
1. Price 2. Policy
3. Product 4. People
5. Process

5. Market Plan can be for-
1. A brand 2. A product
3. Product line 4. All of these
5. None of these

Answers

1. (2) 2. (1) 3. (2) 4. (3) 5. (4)

Continue Next Page...

भारतीय स्टेट बैंक
State Bank of India
With you - all the way

SBI P.O. Solved Paper
Held on: 18-04-10

Continue Next Page...

Held on:
18-04-10

SBI P.O. Solved Paper

REASONING ABILITY

1. In a certain code language 'how many goals scored' is written as '5 3 9 7'; 'many more matches' is written as '9 8 2' and 'he scored five' is written as '1 6 3'. How is 'goals' written in that code language ?
(1) 5 (2) 7 (3) 5 or 7
(4) Data inadequate
(5) None of these

2. In a certain code TEMPORAL is written as OLDSMBSP. How is CONSIDER written in that code?
(1) RMNBSFEJ (2) BNMRSFEJ
(3) RMNBJEFS (4) TOPDQDCH
(5) None of these

3. How many meaningful English words can be made with the letters DLEI using each letter only once in each word ?
(1) None (2) One (3) Two
(4) Three (5) More than three

4. Among A, B, C, D and E each having different weight, D is heavier than only A and C is lighter than B and E. Who among them is the heaviest ?
(1) B (2) E (3) C
(4) Data inadequate
(5) None of these

5. Each odd digit in the number 5263187 is substituted by the next higher digit and each even digit is substituted by the previous lower digit and the digits so obtained are rearranged in ascending order, which of the following will be the third digit from the left end after the rearrangement ?
(1) 2 (2) 4 (3) 5
(4) 6 (5) None of these

6. Pratap corrrectly remembers that his mother's birthday is before twenty third April but after Nineteenth April, whert as his sister correctly remembers that their mother's birthday is not on or after twenty second April. On which day in April is definitely their mother's birthday ?
(1) Twentieth (2) Twenty-first
(3) Twentieth or twenty-first
(4) Cannot be determined
(5) None of these

7. Ashok started walking towards South. After walking 50 meters he took a right turn and walked 30 meters. He then took a right turn and walked 100 meters. He again took a right turn and walked 30 meters and stopped. How far and in which direction was he from the starting point?
(1) 50 meters South (2) 150 meters North
(3) 180 meters East (4) 50 meters North
(5) None of these

8. If '–' means '+'; '–' means '×'; '×' means '÷' and '+' means '–'; then $15 - 8 \times 6 + 12 + 4 = ?$
(1) 20 (2) 28 (3) $8\frac{4}{7}$
(4) 2 3 (5) None of these

9. Town D is towards East of town F. Town B is towards North of town D. Town H is towards South of town B. Towards which direction is town H from town F ?
(1) East (2) South-East
(3) North-East (4) Data inadequate
(5) None of these

10. How many such pairs of letters are there in the word SEARCHES each of which has as many letters between them in the word as in the English alphabet ?
(1) None (2) One (3) Two
(4) Three (5) More than three

Direction: In each of the questions below are given four statements followed by four conclusions numbered I, II, III 8s IV. You have to take the given statements to be true even if they seem to be at given conclusions logically follows from the given statements disregarding commonly known facts.

11. **Statements:** All cups are bottles. Some bottles are jugs. No jug is plate. Some plates are tables.
Conclusions:
I. Some tables are bottles.
II. Some plates are cups.
III. No table is bottle.
IV. Some jugs are cups.
(1) Only I follows (2) Only II follows
(3) Only III follows (4) Only IV follows
(5) Only either I or III follows

12. **Statements:** Some chairs are handles. All handles are pots. All pots are mats. Some mats are buses.
Conclusions:
I. Some buses are handles.
II. Some mats are chairs.
III. No bus is handle.
IV. Some mats are handles.
(1) Only I, II and IV follow
(2) Only II, III and IV follow
(3) Only either I or III and II follow
(4) Only either I or III and IV follow
(5) Only either I or III and II and IV follow

13. **Statements:** All birds are horses. All horses are tigers. Some tigers are lions. Some lions are monkeys.
Conclusions:
I. Some tigers are horses.
II. Some monkeys are birds.
III. Some tigers are birds.
IV. Some monkeys are horses.
(1) Only I and III follow
(2) Only I, II and III follow
(3) Only II, III and IV follow
(4) All I, II, III and IV follow
(5) None of these

14. **Statements:** Some benches are walls. All walls are houses. Some houses are jungles. All jungles are roads.
Conclusions:
I. Some roads are benches.
II. Some jungles are walls.
III. Some houses are benches.
IV. Some roads are houses.
(1) Only land II follow
(2) Only I and III follow
(3) Only III and IV follow
(4) Only II, III and IV follow
(5) None of these

15. **Statements:** Some sticks are lamps. Some flowers are lamps. Some lamps are dresses. All dresses are shirts.
Conclusions:
I. Some shirts are sticks.
II. Some shirts are flowers.
III. Some flowers are sticks.
IV. Some dresses are sticks.
(1) None follows (2) Only I follows
(3) Only II follows (4) Only III follows
(5) Only IV follows

Direction: Study the following information carefully and answer the questions given below:

A, B, C, D, E, F, G and H are eight employees of an organization working in three departments viz. Personnel, Administration and Marketing with not more than three of them in any department. Each of them has a different choice of sports from football, cricket, volleyball, badminton, lawn tennis, basketball, hockey and table tennis not necessarily in the same order.

D works in Administration and does not like either football or cricket. F works in Personnel with only A who likes table tennis. Eand H do not work in the same department as D. C likes hockey and does

not work in marketing. G does not work in administration and does not like either cricket or badminton. One of those who work in administration likes football. The one who likes volleyball works in personnel. None of those who work in administration likes either badminton or lawn tennis. H does not like cricket.

16. Which of the following groups of employees work in Administration department ?
    (1) EGH (2) AF (3) BCD
    (4) BGD (5) Data inadequate
17. In which department does E work ?
    (1) Personnel (2) Marketing
    (3) Administration (4) Data inadequate
    (5) None of these
18. Which of the following combinations of employee-department-favourite sport is correct?
    (1) E – Administration – Cricket
    (2) F – Personnel – Lawn Tennis
    (3) H – Marketing – Lawn Tennis
    (4) B – Administration – Table Tennis
    (5) None of these
19. What is E's favourite sport ?
    (1) Cricket (2) Badminton
    (3) Basketball (4) Lawn Tennis
    (5) None of these
20. What is G's favourite sport ?
    (1) Cricket (2) Badminton
    (3) Basketball (4) Lawn Tennis
    (5) None of these

Direction: In the following questions, the symbols # and S are used with the following meaning as illustrated below.

P $ Q' means 'P is not smaller than Q'.

P @ Q' means 'P is neither smaller than nor equal to 'Q

'P # Q' means 'P is neither greater than nor equal to Q'.

P δ Q' means 'P is neither greater than nor smaller than Q'.

'P ★ Q' means 'P is not greater than Q'.

Now in each of the following questions assuming the given statements to be true, find which of the four conclusions I, II, III and IV given below them is/are definitely true and give your answer accordingly.

21. **Statements:** H @ T, T # F, F δ E, E ★ V
    Conclusions: I. V $ F II. E @ T
    III. H @ V IV. T # V
    (1) Only I, II and III are true
    (2) Only I, II and IV are true
    (3) Only II, III and IV are true
    (4) Only I, III and IV are true
    (5) All I, II, III and IV are true
22. **Statements:** D#R, R★K, K@F, F$J
    Conclusions: I. J # R II. J # K
    III. R # F IV. K @ D
    (1) Only I, II and III are true
    (2) Only II, III and IV are true
    (3) Only I, III and IV are true
    (4) All I, II, III and IV are true
    (5) None of these
23. **Statements:** N δ B, B $ W, W # H, H ★ M
    Conclusions : I. M @ W II. H @ N
    III. W S N IV. W# N
    (1) Only I is true (2) Only III is true
    (3) Only IV is true
    (4) Only either III or IV is true
    (5) Only either III or IV and I are true
24. **Statements:** R ★ D, D $ J, J # M, M @ K
    Conclusions: I. K # J II. D @ M
    III. R # M
    IV. D @ K
    (1) None is true (2) Only I is true
    (3) Only II is true (4) Only III is true
    (5) Only IV is true
25. **Statements:** M $ K, K @ N, N ★ R, R # W
    Conclusions: I. W @ K II. M $ R
    III. K @ W
    IV. M @ N
    (1) Only I and II are true
    (2) Only I, II and III are true
    (3) Only III and IV are true
    (4) Only II, III and IV are true
    (5) None of these

Direction: Study the following information carefully and answer the questions given below

Following are the conditions for selecting Senior Manager-Credit in a bank. The candidate must—

(i) be a graduate in any discipline with atleast 60 percent marks.

(ii) have post qualification work experience of at least ten years in the Advances Section of a bank.

(iii) be at least 30 years and not more than 40 years as on 1.4.2010. (iv) have secured at least 40 percent marks in the group discussion. (v) have secured at least 50 percent marks in interview. In the case of a candidate who satisfies all the conditions **EXCEPT—**

(A) at (i) above but has secured at least 50 percent marks in graduation and at least 60 percent marks in post graduation in any discipline the case is to be referred to the General Manager Advances.

(B) at (ii) above but has total post qualification work experience of at least seven years out of which at least three years as Manager-Credit in a bank, the case is to be referred to Executive Director.

In each question below details of one candidate is given. You have to take one of the following courses of action based on the information provided and the conditions and sub-conditions given above and mark the number of that course of action as your answer. You are not to assume anything other than the information provided in each question. All these cases are given to you as on 01.04.2010.

Give answer

(1) if the case is to be referred to Executive Director.

(2) if the case is to be referred to General Manager-Advances.

(3) if the data are inadequate to take a decision.

(4) if the candidate is not to be selected.

(5) if the candidate is to be selected.

26. Shobha Gupta has secured 50 percent marks in the Interview and 40 percent marks in the Group Discussion. She has been working for the past eight years out of which four years as Manager-Credit in a bank after completing her B. A. degree with 60 percent marks. She was born on 12th September 1978.

27. Rohan Maskare was born on 8th March 1974. He has been working in a bank for the past twelve years after completing his B.Com. degree with 70 percent marks. He has secured 50 percent marks in both the Group Discussion and the Interview.

28. Prakash Gokhale was born on 4th August 1977. He has secured 65 percent marks in. post graduation and 58 percent marks in graduation. He has been working for the past ten years in the Advances Department of a bank after completing his post graduation. He has secured 45 percent marks in the Group Discussion and 50 percent marks in the Interview.

29. Sudha Mehrotra has been working in the Advances department of a bank for the past twelve years after completing her B.Com. degree with 60 percent marks. She has secured 50 percent marks in the Group Discussion and 40 percent marks in the Interview. She was born on 15th February 1972.

30. Amit Narayan was born on 28th May 1974. He has been working in the Advances department of a bank for the past eleven years after completing his B.Sc. degree with 65 percent marks. He has secured 55 percent marks in the Group discussion and 50 percent marks in the interview.

Direcion: In each question below is given a statement followed by three courses of action numbered (A), (B) and (C). A course of action is a step or administrative decision to be taken for. improvement, follow-up or further action in regard to the problem, policy, etc. On the basis of the information given in the statement, you have to assume everything in the statement to be true, then decide which of the suggested courses of action logically follow(s) for pursuing.

31. **Statement :** A heavy unseasonal downpour during tho last two days has paralysed the, normal life in the state in which five persons were

killed but this has provided a huge relief to the problem of acute water crisis in the state.

Courses of action:

(A) The state government should set up a committee to review the alarming situation.

(B) The state government should immediately remove all the restrictions, on use of potable water in all the major cities in the state.

(C) The state government should send relief supplies to all the affected areas in the state.

(1) None (2) Only (A)
(3) Only (B) and (C) (4) Only (C)
(5) All (A), (B), (C)

32. **Statement:** A large private bank has decided to retrench one-third of its employees in view of the huge losses incurred by it during the past three quarters.

Courses of action:

(A) The Govt. should issue a notification to general public to immediately: stop all transactions with the bank.

(B) The Govt. should direct the bank to refrain from retrenching its employees.

(C) The Govt. should ask the central bank of the country to initiate an enquiry into the bank's activities and submit its report.

(1) None (2) Only (A)
(3) Only (B) (4) Only (C)
(5) Only (A) and (C)

33. **Statement:** Many political activists have decided to stage demonstrations and block traffic movement in the city during peak hours to protest against the steep rise in prices of essential commodities.

Courses of action:

(A) The Govt. should immediately ban all forms of agitations in the country.

(B) The police authority of the city should deploy additional forces all over the city to help traffic movement in the city.

(C) The state administration should carry out preventive arrests of the known criminals staying in the city.

(1) Only (A) (2) Only (B)
(3) Only (C) (4) Only (A) and (B)
(5) None of these

34. **Statement:** The school dropout rate in many districts in the state has increased sharply during the last few years as the parents of these children make them work in the fields owned by others to earn enough for them to get at least one meal a day.

Courses of action:

(A) The Govt. should put up a mechanism to provide foodgrains to the poor people in these districts through public distribution system to encourage the parents to send their wards to school.

(B) The Govt. should close down some of these schools in the district and deploy the teachers of these schools to nearby schools and also ask remaining students to join these schools.

(C) Govt. should issue arrest warrants for all the parents who force their children to work in fields instead of attending classes.

(1) Only (A) (2) Only (B)
(3) Only (C) (4) Only (A) and (B)
(5) None of these

35. **Statement:** One aspirant was killed due to stampede while participating in a recruitment drive of police constables.

Courses of action:

(A) The officials incharge of the recruitment process should immediately be suspended.

(B) A team of officials should be asked to find out the circumstances which led to the death of the aspirant and submit its report within a week.

(C) The Govt. should ask the home department to stagger the number of aspirants over more number of days to avoid such incidents in future.

(1) Only (A) (2) Only (B)
(3) Only (C) (4) Only (B) and (C)
(5) None of these

36. **Effect:** Majority of the employees of the ailing organization opted for voluntary retirement scheme and left the organization with all their

retirement benefits within a fortnight of launching the scheme.

Which of the following can be a probable cause of the above effect ?

(1) The company has been making huge losses for the past five years and is unable to pay salaryto its employees in time.
(2) The management of the company made huge personal gains through unlawful activities.
(3) One of the competitors of the company went bankrupt last year.
(4) The company owns large tracts of land in the state which will fetch huge sum to its owners.
(5) None of these

37. **Statement:** Most of the companies in IT and ITES sectors in India have started hiring from engineering college campuses this year and are likely to recruit much more than yearly recruitment of the earlier years.

Which of the following substantiates the facts stated in the above statement ?

(1) IT and ITES are the only sectors in India which are hiring from engineering college campuses.
(2) Govt. has stepped up recruitment activities after a gap of five years.
(3) The IT and ITES companies have now decided to vi sit the engineering college campuses for tier II cities in India as well.
(4) Availability of qualified engineers will substantially in crease in the near future.
(5) None of these

38. **Cause:** The Govt. has recently increased its taxes or, petrol and diesel by about 10 percent. Which of the following can be a possible effect of the above cause ?

(1) The petroleum companies will reduce the prices of petrol and diesel by about 10 percent.
(3) The petroleum companies will increase the prices of petrol and diesel by about 5 percent.
(4) The petrol pumps will stop selling petrol and diesel till the taxes are rolled back by the govt.
(5) None of these

39. **Statement :** The Govt. has decided to instruct the banks to open new branches in such a way that there is one branch of any of the banks in every village of population 1000 and above or a cluster of villages with population less than 1000 to provide banking services to all the citizens. Which of the following will weaken the step taken by the Govt. ?

(1) The private sector banks in India have stepped up their branch expansion activities in rural India.
(2) Many Govt. owned banks have surplus manpower in its urban branches.
(3) All the banks including those in private sector will follow the govt. directive.
(4) Large number of branches of many Govt. owned banks in the rural areas are making huge losses every year due to lack of adequate business activities.
(5) None of these

Direction: Study the following information carefully and answer the questions given below.

The centre reportedly wants to continue providing subsidy to consumers for cooking gas and kerosene for five more years. This is not good news from the point of view of reining in the fiscal deficit. Mounting subventions for subsidies means diversion of savings by the government from investment to consumption, raising the cost of capital in the process. The government must cut expenditure on subsidies to create more fiscal space for investments in both physical and social infrastructure. It should outline a plan for comprehensive reform in major subsidies including petroleum, food and fertilizers and set goal posts.

40. Which of the following is a conclusion which can be drawn from the facts stated in the above paragraph ?

(1) Subsidy provided by the government under various heads to the citizen increases the cost of capital.
(2) Govt. is unable to withdraw subsidies provided to various items.

(3) Govt. subsidy on kerosene is purely a political decision.
(4) Govt. does not have enough resources to continue providing subsidy on petroleum products.
(5) None of these

41. Which of the following is an inference which can be made from the facts stated in the above paragraph ?
(1) India's fiscal deficit is negligible in (omparison to other emerging economies in the world.
(2) Subsidy on food and fertilizers are essential for growth of Indian economy.
(3) Reform in financial sector will weaken India's position in the international arena.
(4) Gradual withdrawal of subsidy is essential for effectively managing fiscal deficit in India.
(5) None of these

42. Which of the following is an assumption which is implicit in the facts stated in the above paragraph ?
(1) People in India may not be able to pay more for petroleum products.
(2) Many people in India are rich enough to buy petroleum products at market cost.
(3) Govt. may not be able to create more infrastructural facilities if the present level of subsidy continues for a longer time.
(4) Govt. of India has sought assistance from international financial organizations for its infrastructural projects
(5) None of these

Direcion: Study the following information carefully and answer the questions given below.

Poverty measurement is an unsettled issue, both conceptually and methodologically. Since poverty is a process as well as an outcome; many come out of it while others may be falling into it. The net effect of these two parallel processes is a proportion commonly identified as the 'head count ratio', but these ratios hide the fundamental dynamism that characterizes poverty in practice. The most recent poverty reestimates by an expert group has also missed the crucial dynamism. In a study conducted on 13,000 households which represented the crucial dynamism. In a study conducted on 13,000 households which represented the entire country in 1993-94 and again on 2004-05, it was found that in the ten-year period 18.2% rural population moved out of poverty whereas another 22.1 % fell into it over this period. This net increase of about four percentage points was seen to have a considerable variation across states and regions.

43. Which of the following is a conclusion which can be drawn from the facts stated in the above paragraph ?
(1) Accurate estimates of number of people living below poverty line in India is possible to be made.
(2) Many expert groups in India are not interested to measure poverty objectively.
(3) Process of poverty measurement needs to take into account various factors to tackle its dynamic nature.
(4) People living below poverty line remain in that position for a very long time.
(5) None of these

44. Which of the following is an assumption which is implicit in the facts stated in the above paragraph ?
(1) It may not be possible to have an accurate poverty measurement in India.
(2) Level of poverty in India is static over the years.
(3) Researchers avoid making conclusions on poverty measurement data in India.
(4) Govt. of India has a mechanism to measure level of poverty effectively and accurately.
(5) None of these

45. Which of the following is an inference which can be made from the facts stated in the above paragraph ?
(1) Poverty measurement tools in India are outdated.
(2) Increase in number of persons falling into poverty varies considerably across the country over a period of time.
(3) Govt. of India has stopped measuring poverty related studies.

(4) People living in rural areas are more susceptible to fall into poverty over the time.
(5) None of these

Direction: In each of the questions given below which one of the five answer figures on the right should come after the problem figures on the left, if the sequence were continued ?

46. Problem Figure

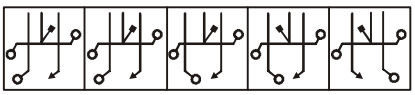

Answer Figure

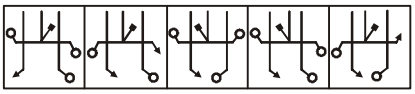

1 2 3 4 5

47. Problem Figure

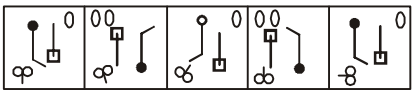

Answer Figure

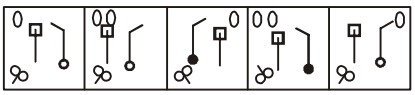

1 2 3 4 5

48. Problem Figure

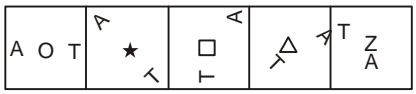

Answer Figure

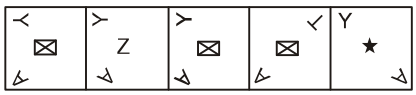

1 2 3 4 5

49. Problem Figure

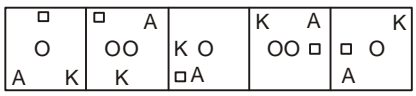

Answer Figure

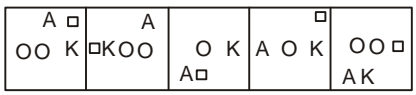

1 2 3 4 5

50. Problem Figure

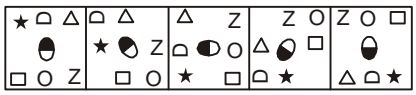

Answer Figure

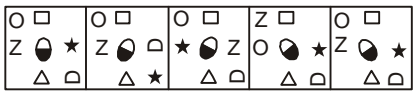

1 2 3 4 5

DATA ANALYSIS AND INTERPRETATION

Direction: Study the following table carefully to answer the questions that follow

Number (n) of candidates (in lakhs) appearing for an entrance examination From six different states and the percentage (p) of candidates clearing the same over the years

STATE	A		B		C		D		E		F	
YEAR	N	P	N	P	N	P	N	P	N	P	N	P
2004	1.23	42	1.04	51	1.11	32	1.32	24	1.23	36	1.33	31
2005	1.05	43	1.12	62	1.07	47	1.15	49	1.18	55	1.24	24
2006	2.04	38	1.48	32	1.08	28	1.96	35	1.42	49	1.58	26
2007	1.98	41	2.07	43	1.19	30	1.88	46	1.36	47	1.79	29
2008	1.66	53	1.81	50	1.56	42	1.83	60	1.73	57	1.86	34
2009	1.57	39	1.73	36	1.64	52	2.01	56	1.69	55	1.95	37

51. What is the respective ratio of total number of candidates clearing the entrance exam from State B in the year 2004 to those clearing the entrance exam from State C in the same year
(1) 221: 148 (2) 218: 143
(3) 148: 221 (4) 143: 218
(5) None of these

52. In which year did the highest number of candidates clear the entrance exam from State D ?
(1) 2008 (2) 2006
(3) 2009 (4) 2007
(5) None of these

53. What is the number of candidates not clearing the entrance exam from State A in the year 2007?
(1) 186820 (2) 11682
(3) 1868200 (4) 1.16820
(5) None of these

54. What is the total numberof candidates clearing the entrance exam from States E and F together in the year 2006 ?
(1) 16160 (2) 110660
(3) 1.1066 (4) 1106600
(5) None of these

55. What is the average number of candidates appearing for the entrance exam from State D in the years 2007, 2008 and 2009 together ?
(1) $1.907\frac{2}{3}$ (2) $18666\frac{1}{3}$
(3) $1.866\frac{1}{3}$ (4) $190666\frac{2}{3}$
(5) None of these

Direction: Study the given information carefully and answer the questions that follow

An urn contains 6 red, 4 blue, 2 green and 3 yellow marbles.

56. If four marbles are picked at random, what is the probability that at least one is blue ?
(1) $\frac{4}{15}$ (2) $\frac{69}{91}$ (3) $\frac{11}{15}$
(4) $\frac{22}{91}$ (5) None of these

57. If two marbles are picked at random, what is the probability that both are red ?
(1) $\frac{1}{6}$ (2) $\frac{1}{3}$ (3) $\frac{2}{15}$
(4) $\frac{2}{5}$ (5) None of these

58. If three marbles are picked at random, what is the probability that two are blue and one is yellow?
(1) $\frac{3}{91}$ (2) $\frac{1}{5}$ (3) $\frac{18}{455}$
(4) $\frac{7}{15}$ (5) None of these

59. If four marbles are picked at random, what is the probability that one is green, two are blue and one is red ?
(1) $\frac{24}{455}$ (2) $\frac{13}{35}$ (3) $\frac{11}{15}$
(4) $\frac{7}{91}$ (5) None of these

60. If two marbles are picked at random, what is the probability that either both are green or both are yellow ?
(1) $\frac{5}{91}$ (2) $\frac{1}{35}$ (3) $\frac{1}{3}$
(4) $\frac{4}{105}$ (5) None of these

Direction: Study the given pie-charts carefully to answer the questions that follow

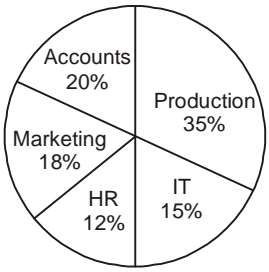

Breakup of number of employees working in different departments of an organisation, the, number of males and the number of employees who recently got promoted in each department break-up of employees working in different departments total number of employees = 3,600 Employees working in different departments:

Break-up of number of males in each department

Total number of males in the organisation = 2,040

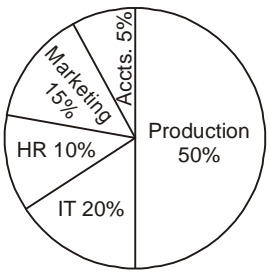

Break-up of number of males working in each department

Break-up of number of employees who recently got promoted in each department

Total number of employees who got promoted = 1,200

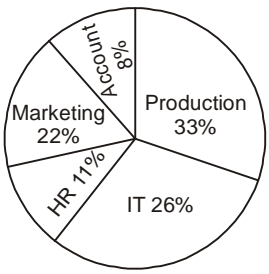

Number of employees who recently got promoted from each department

61. If half of the number of employees who got promoted from the IT department were males, what was the approximate percentage of males who got promoted from the IT department ?
(1) 61 (2) 29 (3) 54
(4) 42 (5) 38

62. What is the total number of females working in the Production and Marketing departments together ?
(1) 468 (2) 812 (3) 582
(4) 972 (5) None of these

63. How many females work in the Accounts department ?
(1) 618 (2) 592 (3) 566
(4) 624 (5) None of these

64. The total number of employees who got promoted from all the departments together was what percent of the total number of employees working in all the departments together ? (Rounded off to the nearest integer)
(1) 56 (2) 21 (3) 45
(4) 33 (5) 51

65. The number of employees who got promoted from the HR department was what percent of the total number of employees working in that department ? (rounded off to two digits after decimal)
(1) 36.18 (2) 30.56 (3) 47.22
(4) 28.16 (5) None of these

Direction: Study the graph carefully to answer the questions that follow

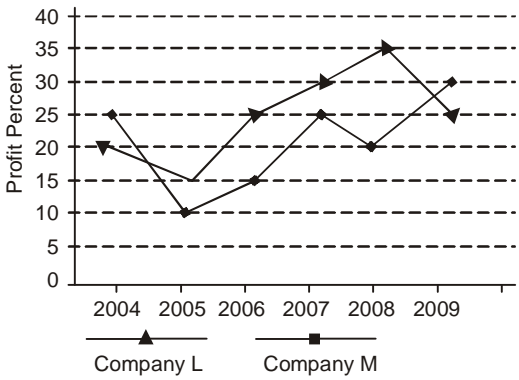

Percent rise in profit of two companies over the years

66. If the profit earned by Company L in the year 2005 was Rs. 1.84 lakhs, what was the profit earned by the company in the year 2006 ?
(1) Rs. 2.12 lakhs (2) Rs. 2.3 lakhs
(3) Rs. 2.04 lakhs
(4) Cannot be determined
(5) None of these

67. If the profit earned by Company M in the year 2008 was Rs. 3.63 lakhs, what was he amount of profit earned by it in the year 2006 ?
(1) Rs. 2.16 lakhs (2) Rs.1.98 lakhs
(3) Rs. 2.42 lakhs
(4) Cannot be determined
(5) None of these

68. What is the average percent rise in profit of Company L over all the years together ?
(1) $15\frac{1}{3}$ (2) $25\frac{1}{3}$ (3) $18\frac{5}{6}$
(4) $21\frac{5}{6}$ (5) None of these

69. Which of the following statements is TRUE with respect to the above graph ?
(1) Company M made the highest profit in the year 2009
(2) Company L made least profit in the year 2005
(3) The respective ratio between the profits earned by Company L and M In the year 2006 was 6:5
(4) Company L made the highest profit in the year 2008
(5) All are true

70. What is the percentage increase in percent rise in profit of Company M in the year 2009 from the previour year ?
(1) 25 (2) 15 (3) 50
(4) 75 (5) None of these

Direction: Study th a information carefully to answer the questions that follow.

A school consisting of a total of 1560 students has boys and girls in the ratio of 7:5 respectively. All the students are enrolled in different types of hobby classes, viz: Singing, Dancing and Painting. One-fifth of the boys are enrolled in only Dancing classes. Twenty percent of the girls are enrolled in only Painting classes. Ten percent of the boys are enrolled in only Singing classes. Twenty four percent of the girls are enrolled in both Singing and Dancing classes together. The number of girls enrolled in only Singing classes is two hundred percent of the boys enrolled in the same. One-thirteenth of the boys are enrolled in all the three classes together. The respective ratio of boys enrolled in Dancing and Painting classes together to the girls enrolled in the same is 2 :1 respectively. Ten percent of the girls are enrolled in only Dancing classes whereas eight percent of the girls are enrolled in both Dancing and Painting classes together. The remaining girls are enrolled in all the three classes together. The number of boys enrolled in Singing and Dancing classes together is fifty percent of the number of girls enrolled in the same. The remaining boys are enrolled in only Painting classes.

71. What is the total number of boys who are enrolled in Dancing ?
(1) 318 (2) 364
(3) 292 (4) 434
(5) None of these

72. Total number of girls enrolled in Singing is approximately what percent of the total number of students in the school ?
(1) 37 (2) 19
(3) 32 (4) 14
(5) 26

73. What is the total number of students enrolled in all the three classes together ?
(1) 135 (2) 164
(3) 187 (4) 142
(5) None of these

74. Number of girls enrolled in only Dancing classes is what percent of the boys enrolled in the same? (rounded off to two digits after decimal)
(1) 38.67 (2) 35.71
(3) 41.83 (4) 28.62
(5) None of these

75. What is the respective ratio of the number of girls enrolled in only Painting classes to the number of boys enrolled in the same ?
(1) 77 : 26 (2) 21 : 73
(3) 26 : 77 (4) 73 : 21
(5) None of these

Direction: Study the table carefully to answer the questions that follow.

Profit (in rs. '000) made by six different shopkeepers over the months

Month / Shopkeeper	October 2009	November 2009	December 2009	January 2010	February 2010	March 2010
P	5.25	6.04	5.84	6.10	5.95	6.02
Q	4.84	4.28	4.97	4.88	5.04	5.12
R	4.99	5.82	5.48	5.45	5.68	5.36
S	5.06	5.11	5.28	5.38	5.44	5.59
T	5.28	4.96	5.31	5.69	4.93	5.72
U	5.94	6.23	5.87	6.07	6.19	6.23

76. What is the respective ratio between the profit earned by shopkeeper U in the months February-2010 and March - 2010 together to that earned by shopkeeper Q in the same months ?
(1) 637: 512 (2) 621 : 508
(3) 512: 637 (4) 508: 621
(5) None of these

77. What is the percent increase in profit of shopkeeper S in the month of December - 2009 over the previous month ? (rounded off to two digits after decimal)
(1) 3.15 (2) 2.67
(3) 2.18 (4) 3.33
(5) None of these

78. Which shopkeeper's profit kept increasing continuously over the given months ?
(1) R (2) Q (3) T
(4) U (5) None of these

79. What is the difference in profit earned by shopkeeper T in January - 2010 from the previous month ?
(1) Rs. 640/- (2) Rs. 420/-
(3) Rs. 380/- (4) Rs. 760/-
(5) None of these

80. What was the average profit earned by shopkeeper R in the months of October – 2009 and November – 2009 together ?
(1) 5405 (2) 5040 (3) 4825
(4) 4950 (5) None of these

Direction: Study the given graph carefully to answer the questions that follow

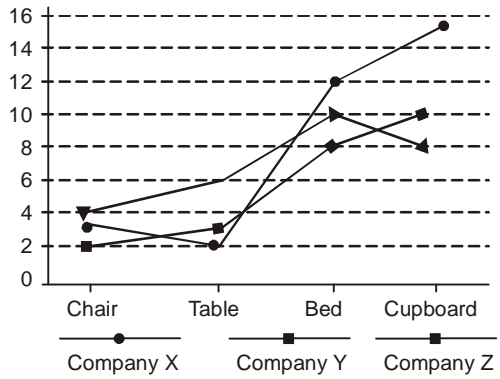

Number of days taken by three carpenters to finish making one piece each of four different items of furniture

81. If Carpenter X and Carpenter Y were to make a chair together how many days would they take?
(1) 1 day (2) 4 days (3) 3 days
(4) 2 days (5) None of these

82. If Carpenters X, Y and Z were to make a table together how many days would they take ?
(1) 4 days (2) 3 days (3) 1 day
(4) 2 days (5) None of these

83. What is the total number of days that Carpenter Z will take to make one piece each of all the four items together ?
(1) 32 days (2) 24 days
(3) $1\frac{1}{59}$ days (4) $1\frac{1}{32}$ days
(5) None of these

84. The radius of a circular field is equal to the side of a square field whose perimeter is 784 feet. What is the area of the circular field ?
(1) 107914 Sq.ft (2) 120736 Sq.ft.
(3) 107362 Sq.ft. (4) 127306 Sq.ft.
(5) None of these

85. In how many different ways can the letters of the word 'STRESS' be arranged
(1) 360 (2) 240
(3) 720
(4) 120
(5) None of these

Direction: Study the given table carefully to answer the questions that follow

Number of people staying in five different localities and the percentage breakup of men, women and children in them

LOCALITY	TOTAL NO. OF PEOPLE	PERCENTAGE		
		MEN	WOMEN	CHILDREN
F	5640	55	35	10
G	4850	34	44	22
H	5200	48	39	13
I	6020	65	25	10
J	4900	42	41	17

86. Total number of people staying in locality J forms approximately what percent of the total number of people staying in locality F ?
(1) 81 (2) 72 (3) 78
(4) 93 (5) 87

87. What is the total number of children staying in localities H and I together ?
(1) 1287 (2) 1278 (3) 1827
(4) 1728 (5) None of these

88. The number of women staying in which locality is the highest ?
(1) H (2) J (3) F
(4) G (5) None of these

89. What is the total number of men and children staying in locality I together
(1) 4115 (2) 4551 (3) 4515
(4) 4155 (5) None of these

90. What is the respective ratio of number of men staying in locality F to the number of men staying in locality H ?
(1) 517: 416 (2) 403: 522
(3) 416: 517 (4) 522: 403
(5) None of these

91. The compound interest earned by Suresh on a certain amount at the end of two years at the rate of 8 p.c.p.a was Rs. 1,414.4. What was the total amount that Suresh got back at the end of two years in the form of principal plus interest earned?
(1) Rs. 9,414.4 (2) Rs. 9,914.4
(3) Rs. 9,014.4 (4) Rs. 8,914.4
(5) None of these

92. The respective ratio of the present ages of a mother and daughter is 7 : 1. Four years ago the respective ratio of their ages was 19:1. What will be the mother's age four years from now ?
(1) 42 years (2) 38 years
(3) 46 years (4) 36 years
(5) None of these

93. Three friends J, K and Ljog around a circular stadium and complete one round in 12, 18 and 20 seconds respectively. In how many minutes will all the three meet again at the starting point
(1) 5 (2) 8 (3) 12
(4) 3 (5) None of these

94. 4 men can complete a piece of work in 2 days. 4 women can complete the same piece of work in 4 days whereas 5 children can complete the same piece of work in 4 days. If, 2 men, 4 women anW 10 children work together, in how many days can the work be completed ?
(1) 1 day (2) 3 days (3) 2 days
(4) 4 days (5) None of these

95. The speed of a boat when travelling downstream is 32 Kms. / Hr. , whereas when travelling upstream it is 28 kms/hr. What is the speed of the boat in still water ?
(1) 27 Kms./Hr. (2) 29 Kms./ Hr.
(3) 31 Kms./ Hr.
(4) Cannot be determined
(5) None of these

Direction: Study the following tables carefully and answer the questions given below

Number of Candidates appeared in a CompetitiveExamination from five centres over the years
NUMBER

Center Year	Mumbai	Delhi	Kolkata	Hydera -bad	Chennai
2001	35145	65139	45192	51124	37346
2002	17264	58248	52314	50248	48932
2003	24800	63309	56469	52368	51406
2004	28316	70316	71253	54196	52315
2005	36503	69294	69632	58350	55492
2006	29129	59216	64178	48230	57365
2007	32438	61345	563041	49178	58492

Approximate-Percentages of candidatesqualified to appeared in the Competitiveexamination from five centres over the years
PERCENTAGE

Mumbai	Delhi	Kolkata	Hyderabad	Chennai
12	24	18	17	9
10	28	12	21	12
15	21	23	25	10
11	27	19	24	8
13	23	16	23	13
14	20	21	19	11
16	19	24	20	14

96. In which of the following years was the difference in number of candidates appeared from Mumbai over the previous year the minimum ?
(1) 2004 (2) 2006 (3) 2007
(4) 2002 (5) None of these

97. In which of the following years was the number of candidates qualified from Chennai, the maximum among the given years ?
(1) 2007 (2) 2006 (3) 2005
(4) 2003 (5) None of these

98. Approximately what was the total number of candidates qualified from Delhi in 2002 and 2006 together ?
(1) 27250 (2) 25230 (3) 30150
(4) 28150 (5) 26250

99. Approximately how many candidates appearing from Kolkata in 2004 qualified in the competitive examination ?
(1) 13230 (2) 13540 (3) 15130
(4) 15400 (5) 19240

100. Approximately what was the difference between the number of candidates qualified from Hyderabad in 2001 and 2002 ?
(1) 1680 (2) 2440 (3) 1450
(4) 2060 (5) 1860

GENERAL AWARENESS / MARKETING / COMPUTERS

101. What is the full form of 'NBFC' as used in the Fir ancial Sector ?
(1) New Banking Finance Company
(2) National Banking & Finance Corporation
(3) New Business Finance & Credit
(4) Non Business Fund Company
(5) None of these

102. 100% concession has been given for travelling in the Indian Railways for patients of ...
(1) AIDS (2) Cancer (3) Swine Flu
(4) T. B. (5) None of these

103. Many a times, we read about Special Drawing Right (SDR) in newspapers. As per its definition, SDR is a monetary unit of the reserve assets of which of the following organizations / agencies?
(1) World Bank
(2) International Monetary Fund (IMF)
(3) Asian Development Bank
(4) Reserve Bank of India
(5) None of these

104. Which of the following is/are the highlights of the Union Budget 2010-11 ?
(A) Number of new steps taken to simplify the Foreign Direct Investment (FDI) regime.
(B) Rs. 16,500 crore provided to ensure that the Public Sector Banks are able to attain a minimum 8% capital (Tier I) by March 2011.
(C) More than Rs. 1,74,000 crore provided for the development of the infrastructure in the country.
(1) Only A (2) Only B
(3) Only C (4) All A, B & C
(5) None of these

105. In how many Routes special tourist trains called 'Bharat Tirth' is to start?
(1) 19 (2) 16 (3) 17
(4) 18 (5) None of these

106. As per the newspaper reports, the Govt. of India made an auction of the Third Generation Spectrum (3G) recently. Which of the following ministries was actively involved in the process a
(1) Ministry of Heavy Industries
(2) Ministry of Science & Technology
(3) Ministry of Commerce
(4) Ministry of Foreign Affairs
(5) None of these

107. As per the recent announcement, the Govt. of India will provide an amount of Rs.48,000 crore to develop Rural Infrastructure in the country. This planned development is being undertaken under which of the following schemes ?
(1) Bharat Nirman
(2) Indira Aawas Yojana
(3) Backward Region Grant Fund
(4) Drought Mitigation Fund
(5) None of these

108. Ladies special trains to be renamed with the Name of ...
(1) Bharat Bhoomi Specials
(2) Sonia Gandhi Specials
(3) Matri Bhoomi Specials
(4) Rajiv Gandhi Specials
(5) None of these

109. How much funds has been allocated to the Unique Identification Authority of India?
(1) Rs 1,500 Crore (2) Rs 1,900 Crore
(3) Rs 1,600 Crore (4) Rs 1,800 Crore
(5) None of these

110. What is the rate of Income Tax for incomesz above Rs 1.6 lakh upto Rs 5 lakh?
(1) 10% (2) 12% (3) 15%
(4) 20% (5) None of these

111. Recently, India took part in "Nuclear New Build 2010 Conference" organized in -
(1) New Delhi (2) London
(3) Paris (4) Hong Kong
(5) None of these

112. What is the reduction in Service Charges on e-tickets?
(1) Sleeper Class Rs. 20 & AC Class Rs. 10
(2) Sleeper Class Rs. 10 & AC Class Rs. 20
(3) Sleeper Class Rs. 30 & AC Class Rs. 20
(4) Sleeper Class Rs. 20 & AC Class Rs. 30
(5) None of these

113. As we know, with the launch of Nano by Tatas, India has become favourite Small Car Destination of the world. Other than India, which of the following countries is also a popular destination of small cars ?
(1) Britain (2) France
(3) Germany (4) Thailand
(5) None of these

114. Imports from China in the Year of 2008-09 in Rs...
(1) 100,000 Crore (2) 140,000 Crore
(3) 147,605 Crore (4) 151,000 Crore
(5) None of these

115. How many new teams have been added in IPL 2010?
(1) 2 (2) 1 (3) 4
(4) 7 (5) None of these

116. Which countries have recently faced Tsunami Waves?
(1) Japan & Chile (2) Sallie & Korea
(3) China & Thailand (4) Japan & China
(5) None of these

117. North Korea and USA decided to resume their peace talks after a gap of several months. Both the countries have a dispute over which of the following issues ?
(1) Bailout package offered by USA
(2) Membership of ASEAN to North Korea
(3) Nuclear programme of North Korea
(4) Soaring relations of China with North Korea
(5) None of these

118. Who amongst the following was the Chairperson of the 13th Finance Commission which submitted its report to the President of India recently ?
(1) Mr. M. V. Kamath (2) Dr. C. Rangarajan
(3) Dr. D. Subbarao (4) Dr. Rakesh Mohan
(5) Dr. Vijay Kelkar

119. As per the news published in various newspapers, the RBI is considering the grant of licence to some new companies, particularly NBFCs to act as full-fledged banks. Which of the following will be considered NBFC ?
(1) NABARD
(2) Life Insurance Corporation of India
(3) Reliance Capital
(4) SEBI
(5) None of these

120. Who has scored the highest individual ODI Score?
(1) Saeed Anwar (Pak)
(2) Charls Coventry (Zim)
(3) Sachin Tendulkar (IND)
(5) Ricky Pointing (Aus)
(5) None of these

121. What is an 'intranet'
(1) Internal internet used to transfer information internally
(2) Internal internet used to transfer information to the outside company
(3) Internal network designed to serve the internal informational needs of a single organization
(4) Internal network designed to transfer the information between two organizations
(5) None of these

122. Which of the following groups of cricket teams was declared joint winner of the Col. C K Naidu Trophy for 2009 ?
(1) Tamil Nadu & Gujarat
(2) Maharashtra & Kerala
(3) Punjab & Delhi
(4) West Bengal & Maharashtra
(5) None of these

123. Kaiane Aldorino who was crowned Miss World 2009 is from which of the following countries?
(1) Germany (2) Russia
(3) Austria (4) Belgium
(5) Gibraltar

124. Which of the following teams won the Davis Cup Tennis Finals 2009 ?
(1) Germany (2) Spain
(3) Russia (4) France
(5) None of these

125. Who amongst the following is the recipient of the "CNN-IBN Indian of the Year" Award for 2009?
(1) Ratan Tata (2) A.R.Rahman
(3) Manmohan Singh (4) Sachin Tendulkar
(5) None of these

126. The deficit reduction plan of which of the following countries was reviewed recently in the meeting of the Finance Ministers of the European Union ?
(1) Germany (2) Romania
(3) Brazil (4) Hungary
(5) Greece

127. The database administrator's function in an organization is —
(1) To be responsible for the more technical aspects of managing the information contained in organizational databases
(2) To be responsible for the executive level aspects of decisions regarding the information management
(3) To show the relationship among entity classes in a data warehouse
(4) To define which data mining tools must be used to extract data
(5) None of these

128. Every device on the Internet has a unique_____ address (also called an "Internet address") that identifies it in the same way that a street address identifies the location of a house.
(1) DH (2) DA (3) IP
(4) IA (5) None of these

129. To send another station a message, the main thing a user has to know is
(1) how the network works
(2) the other station's address
(3) whether the network is packet-switched or circuit-switched
(4) whether this is a voice or data network
(5) None of these

130. In a client/ server model, a client orogram -
(1) asks for information
(2) provides information and files
(3) serves software files to other computers
(4) distributes data files to other computers
(5) None of these

131. Control in design of an information system is used to —
(1) inspect the system and check that it is buiit as per specifications
(2) ensure that the system processes data as it was designed to and that the results are reliable
(3) ensure privacy of data processed by it
(4) protect data from accidental or intentional loss
(5) None of these

132. Each of the following is a true statement except—
(1) on-line systems continually update the master file
(2) in on-line processing, the user enters transactions into a device that is directly connected to the computer system
(3) batch processing is still used today in older systems or in some systems with massive volumes of transactions
(4) information in batch systems will always be up-to-date"
(5) None of these

133. A set of interrelated components that collect, process, store, and distribute information to support decision making and control in an organization best defines -
(1) communications technology
(2) a network
(3) an information system
(4) hardware
(5) None of these

134. Ais a computer connected to two networks.
(1) link (2) server
(3) gateway (4) bridge way
(5) None of these

135. When you save a presentation,
(1) all slides in a presentation are saved in the same file
(2) two files are created; one for graphics and one for content
(3) a file is created for each slide
(4) a file is created for each animation or graphic
(5) None of these

136. In a customer database, a customer's surname would be keyed into a —
(1) row (2) text field
(3) record (4) computed field
(5) None of these

137. Who is the new Prime Minister of Hungry ?
(1) Victor Orban (2) Gorden Bajnai
(3) Jeno Fock (4) Ference Gyurcsany
(5) None of these

138. Storing same data in many places is called
(1) iteration (2) concurrency
(3) redundancy (4) enumeration
(5) None of these

139. Which of the following is the first step in the 'transaction processing cycle', which captures business data through various modes such as optical scanning or at an electronic commerce website ?
(1) Document and report generation
(2) Database maintenance
(3) Transaction processing
(4) Data Entry
(5) None of these

140.CRM (Customer Relationship Management) is—
(1) Apre-sales activity
(2) A tool for lead generation
(3) An ongoing daily activity
(4) The task of a DSA
(5) All of the above

141. Who is the new prime minister of Denmark ?
(1) Anders Fogh Rasmussen
(2) Lars Looke Rasmussen
(3) Poul Nyrup Rasmussen
(4) Poul Hartling
(5) None of these

142. Who is the Author of the book "My China Diary"
(1) Kanwal Sibal (2) Salman Haider
(3) J.N. Dixit (4) Natwar Singh
(5) None of these

143.One of the following is not involved in the Growth Strategies of a Company -
(1) Horizontal integration
(2) Vertical integration
(3) Diversification
(4) Intensification (5) None of these

144.A successful "Blue Ocean Strategy" requires -
(1) Effective communication
(2) Innovative skills
(3) Motivation
(4) All of the above (5) None of these

145.Programs from the same developer , sold bundled together , that provide better integration and share common features , toolbars and menus are known as ....
(1) software suites
(2) integrated software packages
(3) software processing packages
(4) personal information managers
(5) none of these

146.A data warehouse is which of the following ?
(1) Can be updated by the end users
(2) Contains numerous naming conventions and formats
(3) Organized around important subject areas
(4) Contains only current data
(5) None of these

147._____ servers store and manages files for network users.
(1) Authentication (2) Main
(3) Web (4) File
(5) None of these

148.One of the following is not included in the 7 P's of Marketing. Find the same
(1) Product (2) Price
(3) Production (4) Promotion
(5) None of these

149. The target group for SME loans is -
(1) All Businessmen (2) All Professionals
(3) All SSIs (4) All of the above
(5) None of these

150. Home Loans can be best canvassed among -
(1) Builders (2) Flat owners
(3) Land developers (4) Agriculturists
(5) Individuals wanting to buy a flat or house

ENGLISH LANGUAGE

Direction: Read the following passage carefully and answer the questions given below it. Certain words/ phrases have been printec in bold to help you locate them while answering some of the questions.

Governments have traditionally equated economic progress with steel mills and cement factories. While urban centers thrive and city dwellers get rich, hundreds of millions of farmers remain mired in poverty. However, fears of food shortages, a rethinking of antipoverty priorities and the crushing recession in 2008 are causing a dramatic shift in world economic policy in favour of greater support for agriculture.

The last time when the world's farmers felt such love was in the 1970s. At that time, as food prices spiked, there was real concern that the world was facing a crisis in which the planet was simply unable to produce enough grain and meat for an expanding population. Governments across the developing world and international aid organisations plowed investment into agriculture in the early 1970s, while technological breakthroughs, like high-yield strains of important

food crops, boosted production. The result was the Green Revolution and food production exploded.

But the Green Revolution became a victim of its own success. Food prices plunged by some 60% by the late 1980s from their peak in the mid- 1970s. Policymakers and aid workers turned their attention to the poor's other pressing needs, such as health care and education. Farming got starved of resources and investment. By 2004, aid directed at agriculture sank to 3.5% and "Agriculture lost its glitter." Also, as consumers in high-growth giants such as China and India became wealthier, they began eating more meat, so grain once used for human consumption got diverted to beef up livestock. By early 2008, panicked buying by importing countries and restrictions slapped on grain exports by some big producers helped drive prices upto heights not seen for three decades. Making matters worse, land and resources got reallocated to produce cash crops such as biofuels and the result was that voluminous reserves of grain evaporated. Protests broke out across the emerging world and fierce food riots toppled governments.

This spurred global leaders into action. This made them aware that food security is one of the fundamental issues in the world that has to be dealt with in order to maintain administrative and political stability. This also spurred the U.S. which traditionally provisioned food aid from American grain surpluses to help needy nations, to move towards investing in farm sectors around the globe to boost productivity. This move helped countries become more productive for themselves and be in a better position to feed their own people.

Africa, which missed out on the first Green Revolution due to poor policy and limited resources, also witnessed a 'change'. Swayed by the success of East Asia, the primary poverty-fighting method favoured by many policymakers in Africa was to get farmers off their farms and into modern jobs in factories and urban centers. But that strategy proved to be highly insufficient. Income levels in the countryside badly trailed those in cities while the FAO estimated that the number of poor going hungry in 2009 reached an all time high at more than one billion.

In India on the other hand, with only 40% of its farmland irrigated, entire economic boom currently underway is held hostage by the unpredictable monsoon. With much of India's farming areas suffering from drought this year, the government will have a tough time meeting its economic growth targets. In a report, Goldman Sachs predicted that if this year too receives weak rains, it could cause agriculture to contract by 2% this fiscal year, making the government's 7% GDP-growth target look "a bit rich". Another green revolution is the need of the hour and to make it a reality, the global community still has much backbreaking farm work to do.

151. What is the author's main objective in writing the passage
   (1) Criticising developed countries for not bolstering economic growth in poor nations
   (2) Analysing the disadvantages of the Green Revolution
   (3) Persuading experts that a strong economy depends on industrialization and not agriculture
   (4) Making a case for the international society to engineer a second Green Revolution
   (5) Rationalising the faulty agriculture policies of emerging countries

152. Which of the following is an adverse impact of the Green Revolution ?
   (1) Unchecked crop yields resulted in large tracts of land becoming barren
   (2) Withdrawal of fiscal impetus from agriculture to other sectors
   (3) Farmers began soliciting government subsidies for their produce
   (4) Farmers rioted as food prices fell so low that they could not make ends meet
   (5) None of these

153. What is the author trying to convey through the phrase "making the government's 7% GDP growth target look "a bit rich" ?
   (1) India is unlikely to achieve the targeted growth rate
   (2) Allocation of funds to agriculture has raised India's chances of having a high GDP

(3) Agricultural growth has artificially inflated India's GDP and such growth is not real
(4) India is likely to rave one of the highest GDP growth rates
(5) A large portion of India's GDP is contributed by agriculture

154. Which of the following factors was/were responsible for the neglect of the farming sector after the green revolution ?
(A) Steel and cement sectors generated more revenue for the government as compared to agriculture.
(B) Large scale protests against favouring agriculture at the cost of other important sectors such as education and healthcare.
(C) Attention of policy makers and aid organizations was diverted from agriculture to other sectors.
(1) None (2) Only (C)
(3) Only (B) & (C) (4) Only (A) 8s (B)
(5) All (A), (B) & (C)

155. What prompted leaders throughout the world to take action to boost the agriculture sector in 2008?
(1) Coercive tactics by the U.S. which restricted food aid to poor nations
(2) The realization of the link between food security and political stability
(3) Awareness that performance in agriculture is necessary in order to achieve the targeted GDP
(4) Reports that high-growth countries like China and India were boosting their agriculture sectors to capture the international markets
(5) Their desire to influence developing nations to slow down their industrial development.

156. What motivated the U.S. to focus on investing in agriculture across the globe ?
(1) To make developing countries become more reliant on U.S. aid
(2) To ensure grain surpluses so that the U.S. had no need to import food
(3) To make those countries more self sufficient to whom it previously provided food
(4) To establish itself in the market before the high-growth giants such as India and China could establish themselves
(5) None of these

157. What impact did the economic recession of 2008 have on agriculture ?
(1) Governments equated economic stability with industrial development and shifted away from agriculture
(2) Lack of implementation of several innovative agriculture programmes owing to shortage of funds
(3) It prompted increased investment and interest in agriculture
(4) The GDP as targeted by India was never achieved because of losses in agriculture
(5) None of these

158. What encouraged African policymakers to focus on urban jobs ?
(1) Misapprehension that it would alleviate poverty as it did in other countries
(2) Rural development outstripped urban development in many parts of Africa
(3) Breaking out of protests in the country and the fear that the government would topple
(4) Blind imitation of western models of development
(5) None of these

159. Which of the following had contributed to exorbitant food prices in 2008 ?
(A) Hoarding of food stocks by local wholesalers which inadvertently created a food shortage.
(B) Export of foodgrains was reduced by large producers.
(C) Diverting resources from cultivation of foodgrains to that of more profitable crops.
(1) None (2) Only (C)
(3) Only (B) (4) All (A), (B) & (C)
(5) Only (B) & (C)

160. Which of the following is true about the state of agriculture in India at present ?
(A) Of all the sectors, agriculture needs the highest allocation of funds.
(B) Contribution of agriculture to India's GDP

this year would depend greatly upon the monsoon rains.

(C) As India is one of the high-growth countries, it has s jrplus food reserves to export to other nations.

(1) Only (A) and (C) (2) Only (C)
(3) Only (B) (4) Only (B) and (C)
(5) None of these

Direction: Choose the word/group of words which is most similar it meaning to the word printed in bold as used in the passage.

161. STARVED
(1) Deprived (2) Disadvantaged
(3) Hungry (4) Fasting
(5) Emaciated

162. SLAPPED
(1) Beaten (2) Imposed
(3) Withdrawn (4) Avoided
(5) Persuaded

163. PLOWED
(1) Cultivated (2) Bulldozed
(3) Recovered (4) Instilled
(5) Withdrew

Direction: Choose the word/phrase which is most opposite in meaning to the word printed in bold as used in the passage.

164. PRESSING
(1) Unpopular (2) Undemanding
(3) Unobtrusive (4) Unsuitable
(5) Unimportant

165. EVAPORATED
(1) Absorbed (2) Accelerated
(3) Grew (4) Plunged
(5) Mismanaged

Direction: Which of the phrases (1), (2),(3) and (4) given below each statement should be placed in the blank space provided so as to make a meaningful and grammatically correct sentence ? If none of the sentences is appropriate, mark (5) i.e. 'None of these' as the answer.

166. Refuting the rationale behind frequent agitations for formation of separate States, a recent report
(1) proved that such agitations result in loss of governmental property
(2) indicated that the formation of small states does not necessarily improve the economy
(3) suggested that only large scale agitations have been effective in bringing out desired change in the past
(4) recommended dividing large States into smaller ones to improve governance
(5) None of these

167. Overlooking the fact that water scarcity intensifies during summer,
(1) the government issued guidelines to all builders to limit their consumption to acceptable limits
(2) provision for rainwater harvesting has been made to aid irrigation in drought prone areas
(3) the water table did not improve even after receiving normal monsoon in the current year
(4) many residential areas continue to use swimming pools, wasting large quantities of water
(5) None of these

168. He has lost most of his life's earning in the stock market but
(1) He still seems to be leading his life luxuriously and extravagantly
(2) he could not save enough to repay his enormous debts
(3) stock market is not a safe option to invest money unless done with caution
(4) experts have been suggesting to avoid investments in stock market because of its unpredictable nature
(5) None of these

169. Achieving equality for women is not only a laudable goal,
(1) political reforms are also neglected preventing women from entering legislatures and positions of power
(2) the problem is also deep rooted in the society and supported by it
(3) their empowerment is purposefully hampered by people with vested interests in all sections of the society

(4) it is also equally difficult to achieve and maintain for a long term
(5) None of these

170. _____or else they would not keep electing him year after year.
(1) The party leader gave a strong message to the mayor for improving his political style
(2) Owing to numerous scandals against the mayor, he was told to resign from the post immed iately
(3) The mayor threatened the residents against filing a complaint against him
(4) The residents must really be impressed with the political style of their mayor
(5) None of these

Direction: Each question below has two blanks, each blank indicating that something has been omitted. Choose the set of words for each blank that best fits the meaning of the sentence as a whole.

171. Drawing attention to the pitfalls of_____solely on Uranium as a fuel for nuclear reactors, Indian scientists warned that Uranium will not last for long and thus research on Thorium as its____ must be revived.

(1) using,	substitute
(2) believing,	replacement
(3) depending,	reserve
(4) reckoning,	option
(5) relying,	alternative

172. In an effort to provide _____ for higher education to all, most of the universities have been providing education without adequate infrastructure, thus churning out _____ graduates every year.

(1) chances,	fresh
(2) platform,	capable
(3) opportunities,	unemployable
(4) prospects,	eligible
(5) policy,	incompetent

173. The move to allow dumping of mercury _____ an outcry from residents of the area who _____ that high levels of mercury will affect their health and destroy ecologically sensitive forest area.

(1) resulted,	insist
(2) provoked,	fear
(3) incited,	determined
(4) activated,	accept
(5) angered,	believe

174. _____ has been taken against some wholesale drug dealers for dealing in surgical items without a valid license and maintaining a stock of _____ drugs.

(1) Note,	overwhelming
(2) Step,	impressive
(3) Execution,	outdated
(4) Action,	expired
(5) Lawsuit,	invalid

175. Even as the _____ else where in the world are struggling to come out of recession, Indian consumers are splurging on consumer goods and to _____ this growth, companies are investing heavily in various sectors.

(1) economies,	meet
(2) countries,	inhibit
(3) governments,	measure
(4) nations,	inflict
(5) companies,	counter

Direction:Rearrange the following sentences (A), (B), (C), (D), (E) and (F) to make a meaningful paragraph and then answer the questions which follow

(A) While these disadvantages of bio fuels are serious, they are the only alternate energy source of the future and the sooner we find solutions to these problems the faster we will be able to solve the problems wo are now facing with gasoline.

(B) This fuel can also help to stimulate jobs locally since they are also much safer to handle thaw" gasoline and can thus have the potential to turnaround a global economy.

(C) These include dependence on fossil fuels for the machinery required to produce biofuel which ends up polluting as much as the burning of fossil fuels on roads and exorbitant cost of biofuels which makes it very difficult for the common man to switch to this option.

(D) This turnaround can potentially help to bring world peace and end the need to depend on foreign countries for energy requirements.

(E) Biofuels are made from plant sources and since these sources are available in abundance and can be reproduced on a massive scale they form an energy source that is potentially unlimited.

(F) However everything is not as green with the biofuels as it seems as there are numerous disadvantages involved which at times overshadow their positive impact.

176. Which of the following sentence should be the **FIFTH** after rearrangement ?
(1) A (2) B (3) C
(4) E (5) F

177. Which of the following sentence should be the **THIRD** after rearrangement ?
(1) A (2) B (3) C
(4) D (5) E

178. Which of the following sentence should be the **FIRST** after rearrangement ?
(1) A (2) B (3) C
(4) D (5) E

179. Which of the following sentence should be the **SIXTH (LAST)** after rearrangement ?
(1) A (2) C (3) D
(4) E (5) F

180. Which of the following sentence should be the **SECOND** after rearrangement ?
(1) A (2) B (3) D
(4) E (5) F

Direction: Which of the phrases (1), (2), (3) and (4) given below each statement should replace the phrase printed in *bold* ***in the sentence to make it grammatically correct ? If the sentence is correct as it is given and 'No correction is required', mark (5) as the answer.***

181. Soon after the Tsunami had killed thousands of people along the coasts of southern India, parliament **psssas a bill that proposed** to set up an institutional mechanism to respond promptly to natural disasters.
(1) passed a bill that proposed
(2) passes a bill with purpose
(3) pass a bill proposing
(4) passed a bill which propose
(5) No correction required

182. Denial of wages forced scientists and teachers at the agriculture universities throughout the country **to go on strike,** crippling crucial research that could help the state of agriculture in the country.
(1) from going on strike
(2) which went on strike
(3) on going for a strike
(4) for going to strike
(5) No correction required

183. In an attempt to boost their profits many edible oil producing companies have been engaging themselves in propaganda against commonly used oils and. promoting exotic and expensive varieties of oils **as more healthier options.**
(1) as most healthiest options
(2) as less healthy option
(3) as a healthier option
(4) as much healthiest option
(5) No correction required

184. Thanks to numerous government initiatives, rural masses **which was earlier unaware** of the luxuries of urban ways of living are now connected to the same lifestyle.
(1) who was earlier unaware
(2) which were earlier aware
(3) who were earlier conversant
(4) who were earlier unaware
(5) No correction required

185. Over the last few months, **while most industries are** busy in restructuring operations, cutting costs and firing, the Indian pharmaceutical and healthcare industry was adding manpower and giving salary hikes.
(1) as many industries are
(2) while most industries were
(3) while many industries is
(4) where many industries were
(5) No correction required

Direction: In the following passage there are blanks, each of which]'as been numbered. These numbers are printed below the passage and against each, five words/phrases are suggested, one of which fits the blank appropriately. Find out the appropriate word/ phrase in each case.

There is a considerable amount of research about the factors that make a company innovate. So is it possible to create an environment **(186)** to innovation? This is a particularly pertinent **(187)** for India today. Massive problems in health, education etc. **(188)** be solved using a conventional approach but **(189)** creative and innovative solutions that can ensure radical change and **(190).** There are several factors in India's **(191).** Few countries have the rich diversity that India or its large, young population **(192).** While these **(193)** innovation policy interventions certain additional steps are also required. These include **(194)** investment in research and development by **(195)** the government and the private sector, easy transfer of technology from the academic world etc. To fulfill its promise of beng prosperous and to be at the forefront, India must be innovative.

186. (1) stimuli (2) conducive (3) incentive (4) facilitated (5) impetus
187. (1) objective (2) controversy (3) doubt (4) question (5) inference
188. (1) cannot (2) possibly (3) should (4) never (5) must
189. (1) necessary (2) apply (3) need (4) consider (5) requires
190. (1) quantity (2) advantages (3) increase (4) chaos (5) growth
191. (1) challenges (2) praises (3) favour (4) leverage (5) esteem
192. (1) blessed (2) enjoys (3) endows (4) prevails (5) occurs
193. (1) aid . (2) jeopardise (3) promotes (4) endure (5) cater
194. (1) acute (2) utilising (3) restricting (4) inspiring (5) increased
195. (1) both (2) besides (3) combining (4) participating (5) a ;o

Direction: In each of the following questions four words are given of which two words are** most nearly the same or opposite **in meaning. Find the two words which are most nearly the same or opposite in meaning and indicate the number of the correct letter combination, by darkening the appropriate oval in your answer sheet.

196. (A) **consent** (B) **nascent** (C) **emerging** (D) **insecure**
(1) A–C (2) B–D (3) B–C (4) A–D (5) A–B
197. (A) **elated** (B) **eccentric** (C) **explicit** (D) **abnormal**
(1) A–B (2) B–D (3) A–C (4) A–D (5) D–C
198. (A) **abundance** (B) **incomparable** (C) **projection** (D) **plethora**
(1) A–C (2) A–B (3) C–D (4) B–D (5) A–D
199. (A) **purposefully** (B) **inaccurately** (C) **inadvertently** (D) **unchangeably**
(1) A–C (2) A–B (3) B–C (4) B–D (5) A–D
200. (A) **germane** (B) **generate** (C) **reliable** (D) **irrelevant**
(1) B–D (2) B–C (3) A–B (4) C–D (5) A–D

Answers

1. (3)	2. (1)	3. (2)	4. (4)	5. (2)	6. (2)	7. (4)	8. (2)	9. (4)	10. (2)
11. (5)	12. (5)	13. (1)	14. (3)	15. (1)	16. (3)	17. (2)	18. (5)	19. (1)	20. (4)
21. (5)	22. (5)	23. (5)	24. (1)	25. (5)	26. (1)	27. (5)	28. (2)	29. (4)	30. (5)
31. (4)	32. (4)	33. (2)	34. (1)	35. (4)	36. (2)	37. (4)	38. (5)	39. (3)	40. (2)
41. (4)	42. (3)	43. (3)	44. (1)	45. (5)	46. (4)	47. (2)	48. (3)	49. (1)	50. (5)
51. (1)	52. (3)	53. (5)	54. (2)	55. (4)	56. (2)	57. (5)	58. (3)	59. (1)	60. (5)
61. (5)	62. (3)	63. (1)	64. (4)	65. (2)	66. (2)	67. (3)	68. (5)	69. (1)	70. (4)
71. (4)	72. (5)	73. (1)	74. (1)	75. (3)	76. (2)	77. (4)	78. (5)	79. (3)	80. (1)
81. (5)	82. (3)	83. (1)	84. (2)	85. (5)	86. (5)	87. (2)	88. (4)	89. (3)	90. (1)
91. (2)	92. (3)	93. (4)	94. (1)	95. (5)	96. (5)	97. (1)	98. (1)	99. (2)	100. (5)
101. (5)	102. (2)	103. (2)	104. (4)	105. (2)	106. (4)	107. (1)	108. (3)	109. (2)	110. (1)
111. (2)	112. (2)	113. (5)	114. (3)	115. (3)	116. (1)	117. (3)	118. (5)	119. (3)	120. (3)
121. (1)	122. (1)	123. (5)	124. (2)	125. (2)	126. (5)	127. (1)	128. (3)	129. (2)	130. (1)
131. (4)	132. (4)	133. (3)	134. (3)	135. (1)	136. (1)	137. (2)	138. (3)	139. (4)	140. (5)
141. (2)	142. (2)	143. (4)	144. (4)	145. (1)	146. (3)	147. (4)	148. (5)	149. (4)	150. (5)
151. (4)	152. (4)	153. (1)	154. (2)	155. (2)	156. (3)	157. (3)	158. (1)	159. (5)	160. (3)
161. (1)	162. (2)	163. (2)	164. (2)	165. (3)	166. (2)	167. (4)	168. (5)	169. (4)	170. (4)
171. (5)	172. (2)	173. (2)	174. (4)	175. (1)	176. (3)	177. (4)	178. (5)	179. (1)	180. (2)
181. (1)	182. (5)	183. (5)	184. (2)	185. (2)	186. (2)	187. (4)	188. (1)	189. (5)	190. (5)
191. (3)	192. (3)	193. (3)	194. (5)	195. (1)	196. (3)	197. (2)	198. (5)	199. (1)	200. (5)

Introducing
New Release

Price: 210
ISBN: 978-93-81362-10-5

- *We have great Pleasure to present this book Bank PO Self Study Guide according to the new trends of SBI Bank PO exam.*
- *This book is divided into four sections, namely*
  General Awareness
  Numerical Aptitude
  Mental Ability
  English Language
- *Each section of the book have been compiled with well experienced persons and subject matter specialists.*
- *We quite confident that this book will very useful for SBI Bank PO exam aspirants.*
- *We are thankful to our writers and editors for their contribution, endeavour andsupport to bring out this book in a short time.*

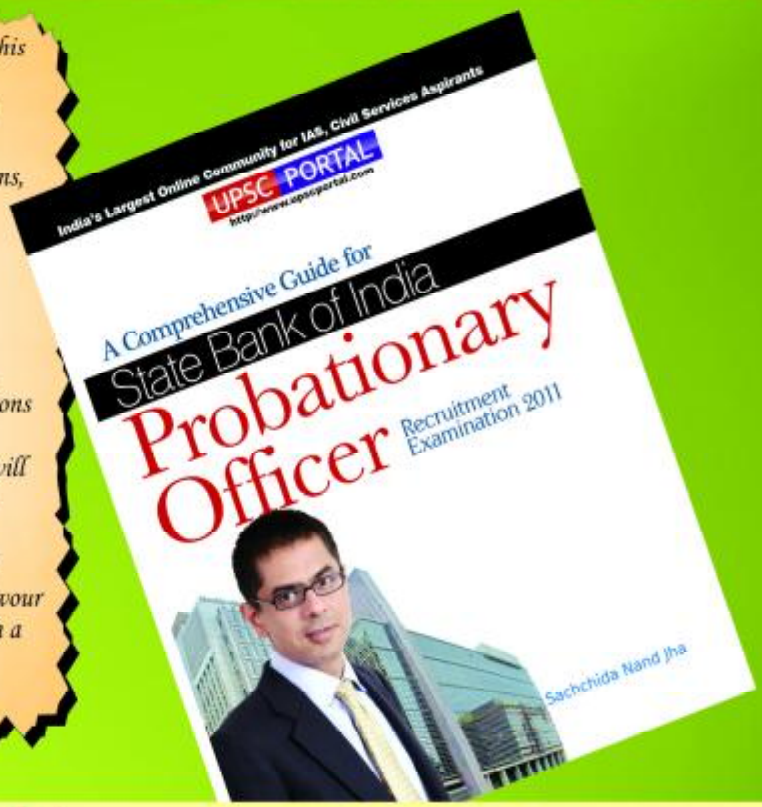

A Comprehensive Guide for

State Bank of India
Probationary Officer

ORDER ONLINE

Recruitment Examination 2011

Click Below Links to Order Online:

- http://www.bankpoclerk.com/community/online/sbi-probationary-officer-guide
- http://upscportal.com/civilservices/order-form/sbi-probationary-officer-guide
- http://www.flipkart.com/books/9381362105?affid=kalinjargm

Please Visit WWW.BANKPOCLERK.COM For Latest Free Downloads, Bank Jobs, Exam Papers, Exam Notifications, News, Books and Useful Study Materials.

JOIN BANKPOCLEARK.COM Online Community... ITS FREE!!

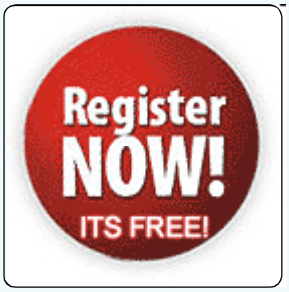

Get Bank PO, CLERK Alerts In Your E-mail

http://www.bankpoclerk.com/community/newsletter

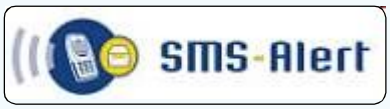

Get Bank PO, CLERK Alerts on Your Mobile Phone.

http://www.bankpoclerk.com/sms-alerts