JEE (Advanced) – 2015
(Physics, Chemistry and Mathematics)
Code – 1

Time: 3 Hours **Maximum Marks: 264**

READ THE INSTRUCTIONS CAREFULLY

GENERAL:

1. This sealed booklet is your Question Paper. Do not break the seal till you are instructed to do so.
2. The question paper CODE is printed on the left hand top corner of this sheet and the right hand top corner of the back cover of this booklet.
3. Use the Optical Response Sheet (ORS) provided separately for answering the questions.
4. The ORS CODE is printed on its left part as well as the right part. Ensure that both these codes are identical and same as that on the question paper booklet. If not, contact the invigilator.
5. Blank spaces are provided within this booklet for rough work.
6. Write your name and roll number in the space provided on the back cover of this booklet.
7. After breaking the seal of the booklet, verify that the booklet contains **32** pages and that all the **60** questions along with the options are legible.

QUESTION PAPER FORMAT AND MARKING SCHEME:

8. The question paper has three parts: Physics, Chemistry and Mathematics. Each part has three sections.
9. Carefully read the instructions given at the beginning of each section.
10. Section 1 contains 8 questions. The answer to each question is a single digit integer ranging from 0 to 9 (both inclusive)
    Marking scheme: +4 for correct answer and 0 in all other cases.
11. Section 2 contains 10 multiple choice questions with one or more than one correct option.
    Marking scheme: +4 for correct answer, 0 if not attempted and -2 in all other cases.
12. Section 3 contains 2 'match the following' type questions and you will have to match entries in Column I with the entries in Column II.
    Marking scheme: <u>for each entry in column I,</u> +2 for correct answer, 0 if not attempted and –1 in all other cases.

OPTICAL RESPONSE SHEET:

13. The ORS consists of an original (top sheet) and its carbon-less copy (bottom sheet).
14. Darken the appropriate bubbles on the original by applying sufficient pressure. This will leave an impression at the corresponding place on the carbon-less copy.
15. The original is machine – gradable and will be collected by the invigilator at the end of the examination.
16. You will be allowed to take away the carbon-less copy at the end of the examination.
17. Do not tamper with or mutilate the ORS.
18. Write your name, roll number and the name of the examination centre and sign with pen in the space provided for this purpose on the original. **Do not write any of these details anywhere else.** Darken the appreciate bubble under each digit of your roll number.

PART I: PHYSICS

SECTION 1 (Maximum Marks: 32)

- This section contains EIGHT questions
- The answer to each question is a **SINGLE DIGIT INTEGER** ranging from 0 to 9, both inclusive
- For each question, darken the bubble corresponding to the integer in the ORS
- Marking scheme :
  +4 If the bubble corresponding to the answer is darkened
  0 In all other cases

1.

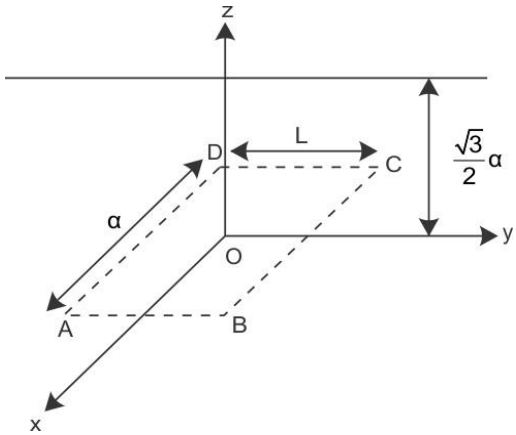

An infinitely long uniform line charge distribution of charge per unit length λ lies parallel to the y-axis in the y-z plane at $z = \frac{\sqrt{3}}{2}a$ (see figure). If the magnitude of the flux of the electric field through the rectangular surface $ABCD$ lying in the x-y plane with its centre at the origin is $\frac{\lambda L}{n\varepsilon_0}$ (ε_0 = permittivity of free space), then the value of n is

2. Consider a hydrogen atom with its electron in the nth orbital. An electromagnetic radiation of wavelength 90 nm is used to ionize the atom. If the kinetic energy of the ejected electron is 10.4 eV, then the value of n is (hc = 1242 eV nm)

3. A bullet is fired vertically upwards with velocity v from the surface of a spherical planet. When it reaches its maximum height, its acceleration due to the planet's gravity is $1/4^{th}$ of its value at the surface of the planet. If the escape velocity from the planet is $v_{esc} = v\sqrt{N}$, then the value of N is (ignore energy loss due to atmosphere)

4.

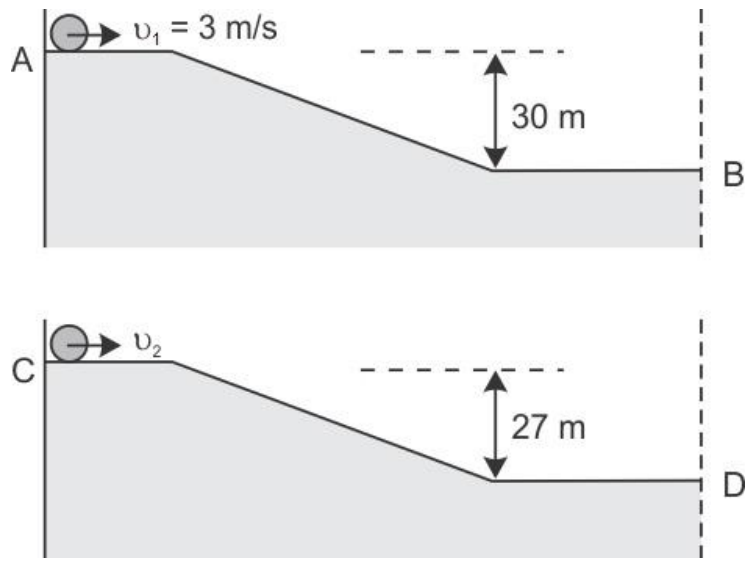

Two identical uniform discs roll without slipping on two different surfaces AB and CD (see figure) starting at A and C with linear speeds v_1 and v_2, respectively, and always remain in contact with the surfaces. If they reach B and D with the same linear speed and v_1 = 3 m/s, then v_2 in m/s is (g = 10 m/s^2)

5. Two spherical stars A and B emit blackbody radiation. The radius of A is 400 times that of B and A emits 10^4 times the power emitted from B. The ratio $\left(\frac{\lambda_A}{\lambda_B}\right)$ of their wavelengths λ_A and λ_B at which the peaks occur in their respective radiation curves is

6. A nuclear power plant supplying electrical power to a village uses a radioactive material of half life T years as the fuel. The amount of fuel at the beginning is such that the total power requirement of the village is 12.5% of the electrical power available from the plant at that time. If the plant is able to meet the total power needs of the village for a maximum period of nT years, then the value of n is

7.

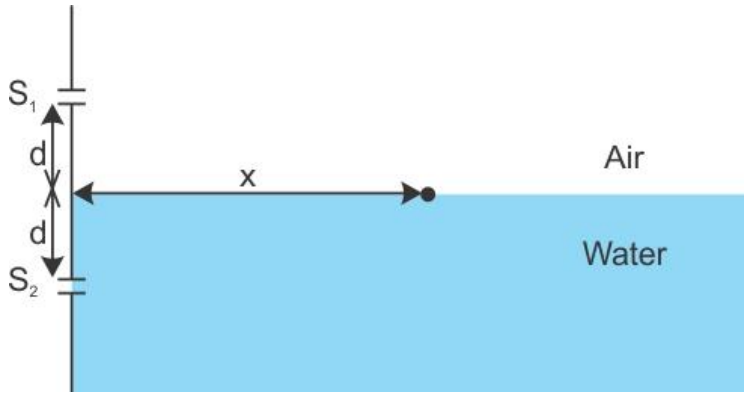

A Young's double slit interference arrangement with slits S_1 and S_2 is immersed in water (refractive index = 4/3) as shown in the figure. The positions of maxima on the surface of water are given by $x^2 = p^2m^2\lambda^2 - d^2$, where λ is the wavelength of light in air (refractive index = 1), $2d$ is the separation between the slits and m is an integer. The value of p is

8.

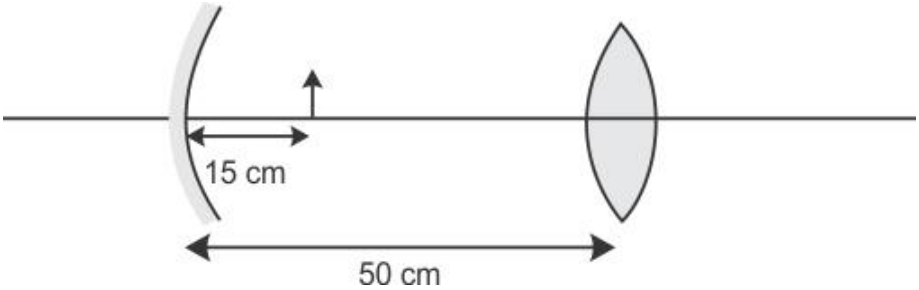

Consider a concave mirror and a convex lens (refractive index = 1.5) of focal length 10 cm each, separated by a distance of 50 cm in air (refractive index = 1) as shown in the figure. An object is placed at a distance of 15 cm from the mirror. Its erect image formed by this combination has magnification M_1. When the set-up is kept in a medium of refractive index 7/6, the magnification becomes M_2. The magnitude $\left|\frac{M_2}{M_1}\right|$ is

SECTION 2 (Maximum Marks: 40)

- This section contains **TEN** questions
- Each question has **FOUR** options (A), (B), (C) and (D). **ONE OR MORE THAN ONE** of these four option(s) is(are) correct
- For each question, darken the bubble(s) corresponding to all the correct option(s) in the ORS
- Marking scheme:
  +4 If only the bubble(s) corresponding to all the correct option(s) is(are) darkened
  0 If none of the bubbles is darkened
  -2 In all other cases

9. Consider a Vernier callipers in which each 1 cm on the main scale is divided into 8 equal divisions and a screw gauge with 100 divisions on its circular scale. In the Vernier callipers, 5 divisions of the Vernier scale coincide with 4 divisions on the main scale and in the screw gauge, one complete rotation of the circular scale moves it by two divisions on the linear scale. Then:

(A) If the pitch of the screw gauge is twice the least count of the Vernier callipers, the least count of the screw gauge is 0.01 mm.

(B) If the pitch of the screw gauge is twice the least count of the Vernier callipers, the least count of the screw gauge is 0.005 mm.

(C) If the least count of the linear scale of the screw gauge is twice the least count of the Vernier callipers, the least count of the screw gauge is 0.01 mm.

(D) If the least count of the linear scale of the screw gauge is twice the least count of the Vernier callipers, the least count of the screw gauge is 0.005 mm.

10. Planck's constant h, speed of light c and gravitational constant G are used to form a unit of length L and a unit of mass M. Then the correct option(s) is (are)

(A) $M \propto \sqrt{c}$

(B) $M \propto \sqrt{G}$

(C) $L \propto \sqrt{h}$

(D) $L \propto \sqrt{G}$

11.

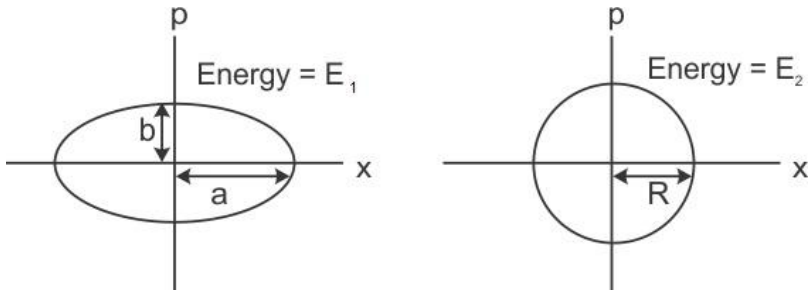

Two independent harmonic oscillators of equal mass are oscillating about the origin with angular frequencies ω_1 and ω_2 and have total energies E_1 and E_2, respectively. The variations of their momenta p with positions x are shown in the figures If $\frac{a}{b} = n^2$ and $\frac{a}{R} = n$, then the correct equation(s) is (are)

(A) $E_1\omega_1 = E_2\omega_2$

(B) $\frac{\omega_2}{\omega_1} = n^2$

(C) $\omega_1\omega_2 = n^2$

(D) $\frac{E_1}{\omega_1} = \frac{E_2}{\omega_2}$

12.

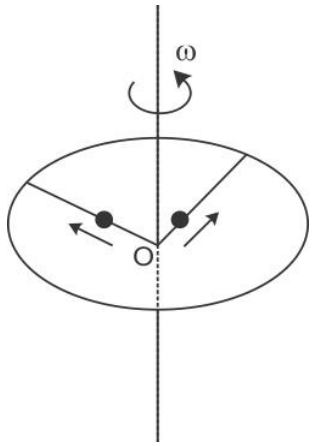

A ring of mass M and radius R is rotating with angular speed ω about a fixed vertical axis passing through its centre O with two point masses each of mass $\frac{M}{8}$ at rest at O. These masses can move radially outwards along two massless rods fixed on the ring as shown in the figure. At some instant the angular speed of the system is $\frac{8}{9}\omega$ and one of the masses is at a distance of $\frac{3}{5}R$ from O. At this instant the distance of the other mass from O is

(A) $\frac{2}{3}R$

(B) $\frac{1}{3}R$

(C) $\frac{3}{5}R$

(D) $\frac{4}{5}R$

13.

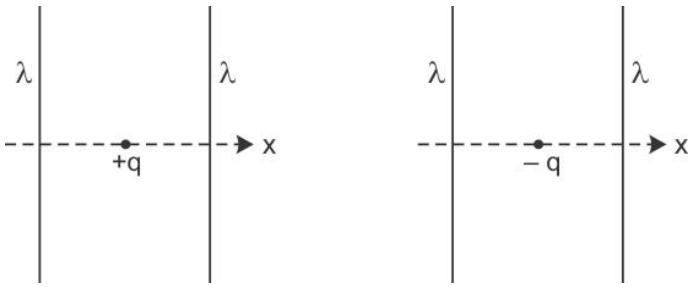

The figures below depict two situations in which two infinitely long static line charges of constant positive line charge density λ are kept parallel to each other. In their resulting electric field, point charges q and $-q$ are kept in equilibrium between them. The point charges are confined to move in the x direction only. If they are given a small displacement about their equilibrium positions, then correct statement(s) is(are)

(A) Both charges execute simple harmonic motion.
(B) Both charges will continue moving in the direction of their displacement.
(C) Charge +q executes simple harmonic motion while charge –q continues moving in the direction of its displacement.
(D) Charge –q executes simple harmonic motion while charge +q continues moving in the direction of its displacement.

14.

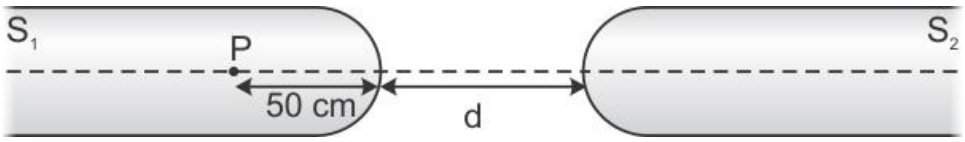

Two identical glass rods S_1 and S_2 (refractive index = 1.5) have one convex end radius of curvature 10 cm. They are placed with the curved surfaces at a distance *d* as shown in the figure, with their axes (shown by the dashed line) aligned. When a point source of light P is placed inside rod S_1 on its axis at a distance of 50 cm from the curved face, the light rays emanating from it are found to be parallel to the axis inside S_2. The distance *d* is

(A) 60 cm
(B) 70 cm
(C) 80 cm
(D) 90 cm

15.

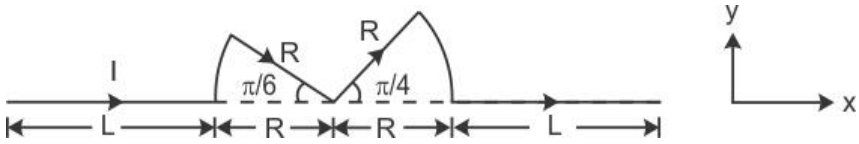

A conductor (showing in the figure) carrying constant current *I* is kept in the x-y plane in a uniform magnetic field $\vec{B}$. If *F* is the magnitude of the total magnetic force acting on the conductor, then the correct statement(s) is(are)

(A) If $\vec{B}$ is along $\hat{z}$, $F \propto$ (L + R)
(B) If $\vec{B}$ is along x, F = 0
(C) If $\vec{B}$ is a long y, F $\propto$ (L + R)
(D) If $\vec{B}$ is along $\hat{z}$, F = 0

16. A container of fixed volume has a mixture of one mole of hydrogen and one mole of helium in equilibrium at temperature *T*. Assuming the gases are ideal, the correct statement(s) is(are)

(A) The average energy per mole of the gas mixture is $2RT$.
(B) The ratio of speed of sound in the gas mixture to that in helium gas is $\sqrt{6/5}$.
(C) The ratio of the rms speed of helium atoms to that of hydrogen molecules is 1/2.
(D) The ratio of the rms speed of helium atoms to that of hydrogen molecules is $1/\sqrt{2}$.

17.

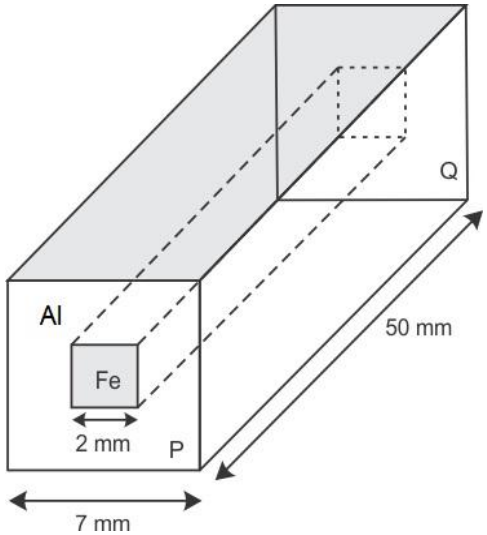

In an aluminum (Al) bar of square cross section, a square hole is drilled and is filled with iron (Fe) as shown in the figure. The electrical resistivities of Al and Fe are $2.7 \times 10^{-8}\ \Omega$ m and $1.0 \times 10^{-7}\ \Omega$ m, respectively. The electrical resistance between the two faces P and Q of the composite bar is

(A) $\frac{2475}{64}\mu\Omega$

(B) $\frac{1875}{64}\mu\Omega$

(C) $\frac{1875}{49}\mu\Omega$

(D) $\frac{2475}{132}\mu\Omega$

18. For photo-electric effect with incident photon wavelength λ, the sopping is V_0. Identify the correct variation(s) of V_0 with λ and $1/\lambda$.

(A)

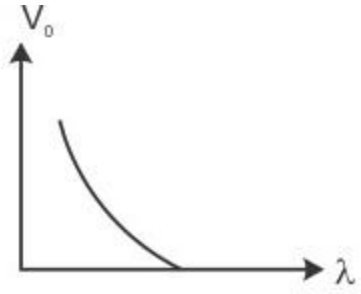

(B)

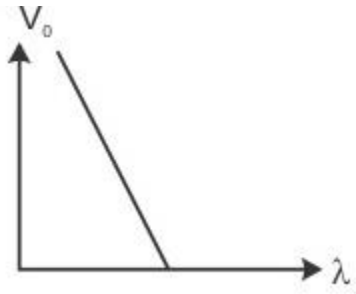

(C)

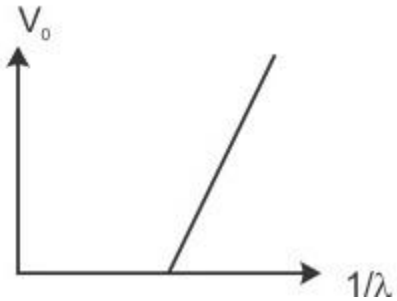

(D)

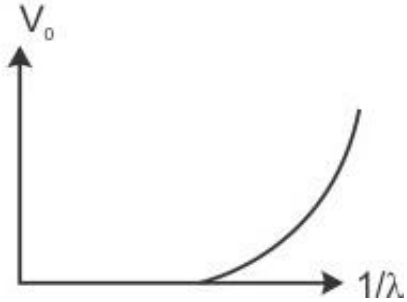

SECTION 3 (Maximum Marks: 16)

- This section contains **TWO** questions
- Each question contains two columns, **Column I** and **Column II**
- **Column I** has **four** entries (A), (B), (C) and (D)
- **Column II** has **five** entries (P), (Q), (R), (S) and (T)
- Match the entries in **Column I** with the entries in **Column II**
- One or more entries in **Column I** may match with one or more entries in **Column II**
- The ORS contains a 4 × 5 matrix whose layout will be similar to the one shown below:

(A)	(P)	(Q)	(R)	(S)	(T)
(B)	(P)	(Q)	(R)	(S)	(T)
(C)	(P)	(Q)	(R)	(S)	(T)
(D)	(P)	(Q)	(R)	(S)	(T)

- For each entry in **Column I**, darken the bubbles of all the matching entries. For example, if entry (A) in **Column I** matches with entries (Q), (R) and (T), then darken these three bubbles in the ORS. Similarly, for entries (B), (C) and (D).
- Marking scheme:
  For each entry in **Column I**
  +2 If only the bubble(s) corresponding to all the correct match(es) is(are) darkened
  0 If none of the bubbles is darkened
  -1 In all other cases

19. Match the nuclear processes given in column I with the appropriate option(s) in column II.

Column I	**Column II**
(A) Nuclear fusion	(P) Absorption of thermal neutrons by $^{235}_{92}U$
(B) Fission in a nuclear reactor	(Q) $^{60}_{27}Co$ nucleus
(C) β-decay	(R) Energy production in stars via hydrogen conversion to helium
(D) γ-ray emission	(S) Heavy water
	(T) Neutrino emission

20. A particle of unit mass is moving along the x-axis under the influence of a force and its total energy is conserved. Four possible forms of the potential energy of the particle are given in column I (a and U_0 are constants). Match the potential energies in column I to the corresponding statement(s) in column II.

Column I	Column II
(A) $U_1(x)=\frac{U_0}{2}\left[1-\left(\frac{x}{a}\right)^2\right]^2$	(P) The force acting on the particle is zero at x = a.
(B) $U_2(x)=\frac{U_0}{2}\left(\frac{x}{a}\right)^2$	(Q) The force acting on the particle is zero at x = 0.
(C) $U_3(x)=\frac{U_0}{2}\left(\frac{x}{a}\right)^2 \exp\left[-\left(\frac{x}{a}\right)^2\right]$	(R) The force acting on the particle is zero at x = –a.
(D) $U_4(x)=\frac{U_0}{2}\left[\frac{x}{a}-\frac{1}{3}\left(\frac{x}{a}\right)^3\right]$	(S) The article experience an attractive force towards x = 0 in the region $\lvert x\rvert<a$
	(T) The particle with total energy $\frac{U_0}{4}$ can oscillate about the point x = –a

PART II: CHEMISTRY

SECTION 1 (Maximum Marks: 32)

- This section contains **EIGHT** questions
- The answer to each question is a **SINGLE DIGIT INTEGER** ranging from 0 to 9, both inclusive
- For each question, darken the bubble corresponding to the correct integer in the ORS
- Marking scheme:
  +4 If the bubble corresponding the answer is darkened
  0 In all other cases

21.

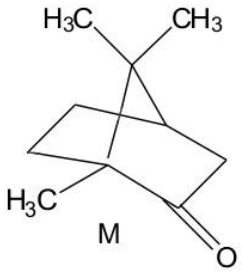

The total number of stereoisomers that can exist for **M** is

22.

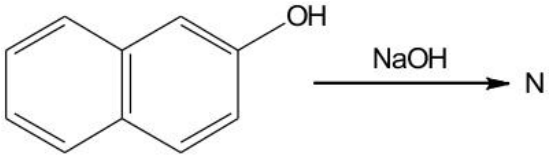

The number of resonance structures for **N** is

23. The total number of lone pairs of electrons in N_2O_3 is

24. For the octahedral complexes of Fe^{3+} in SCN^- (thiocyanato-S) and in CN^- ligand environments, the difference between the spin-only magnetic moments in Bohr magnetons (when approximated to the nearest integer) is
[Atomic number of Fe= 26]

25. Among the triatomic molecules/ions, $BeCl_2$, N_3^-, N_2O, NO_2^+, O_3, SCl_2, ICl_2^-, I_3^- and XeF_2, the total number of linear molecule(s)/ion(s) where the hybridization of the central atom does not have contribution from the d-orbital(s) is
[Atomic number: S=16, Cl=17, I=53 and Xe=54]

26. Not considering the electronic spin, the degeneracy of the second exited state(n=3) of H atom is 9, while the degeneracy of the second exited state of H^- is

27. All the energy released from the reaction $X \rightarrow Y$, $\Delta_r G^\circ = -193$ kJ mol^{-1} is used for oxidizing M^+ as $M^+ \rightarrow M^{3+} + 2e^-$, $E^\circ = -0.25V$.
Under standard conditions, the number of moles of M^+ oxidized when one mole of X is converted to Y is
[F=96500 C mol^{-1}]

28. If the freezing point of a 0.01 molal aqueous solution of a cobalt(III) chloride-ammonia complex (which behaves as strong electrolyte) is -0.0558 °C, the number of chloride(s) in the coordination sphere of the complex is
[K_f of water =1.86K kg mol^{-1}]

SECTION 2 (Maximum Marks: 40)

- This section contains **TEN** questions
- Each question has **FOUR** options (A), (B), (C) and (D). **ONE OR MORE THAN ONE** of these four option(s) is(are) correct
- For each question darken the bubble(s) corresponding to all the correct option(s) in the ORS
- Marking scheme:

  +4 If only the bubble(s) corresponding to all the correct option(s) is(are) darkened

  0 If none of the bubbles is darkened

  –2 In all other cases

29. Compound(s) that on Hydrogenation produce(s) optically inactive compound(s) is(are)

(A)

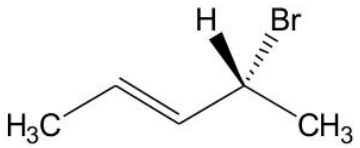

(B)

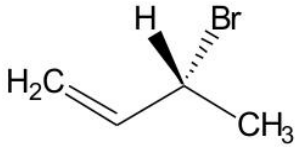

(C)

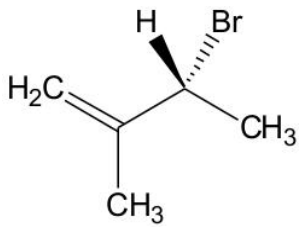

(D)

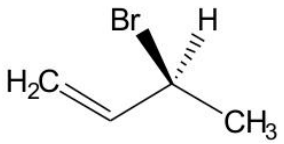

30. The major product of the following reaction is

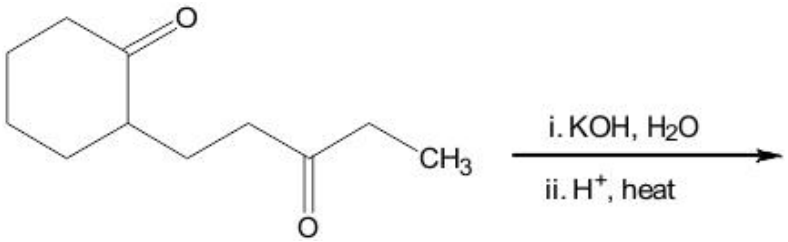

(A)

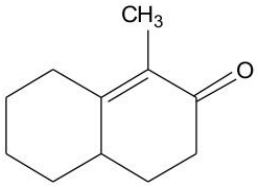

(B)

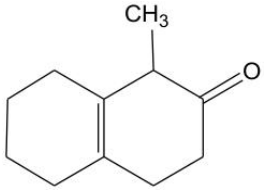

(C)

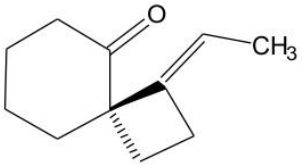

(D)

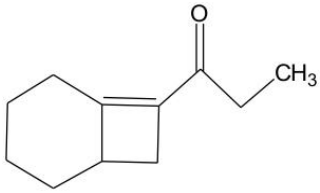

31. In the following reaction the major product is

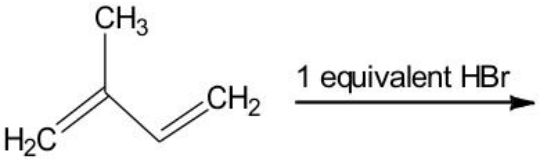

(A)

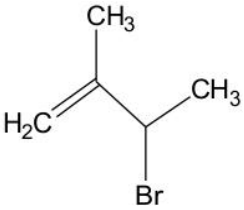

(B)

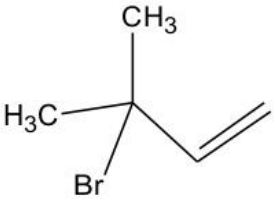

(C)

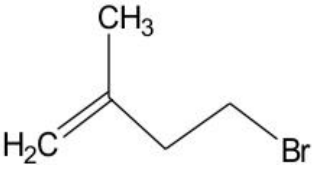

(D)

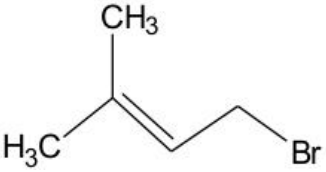

32.

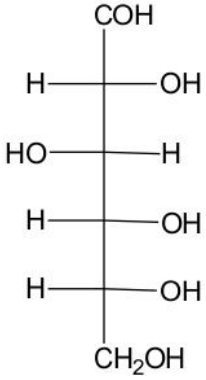

The structure of D-(+)-glucose is

The structure of L-(-)-glucose is

(A)

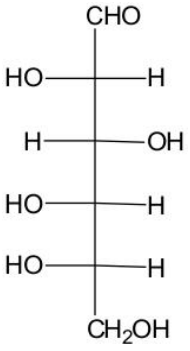

(B)

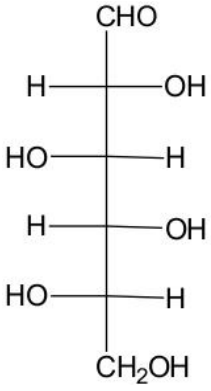

(C)

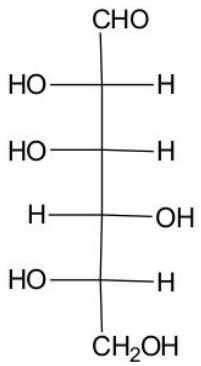

(D)

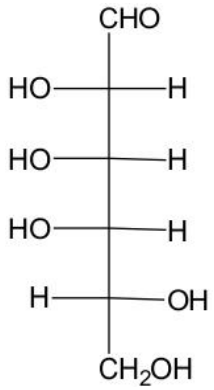

33. The major product of reaction is

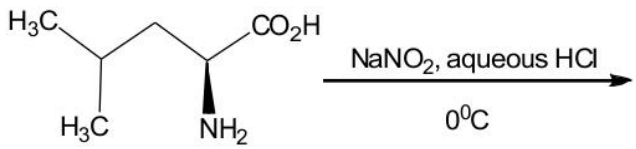

(A)

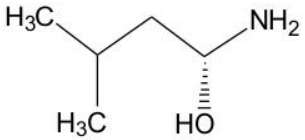

(B)

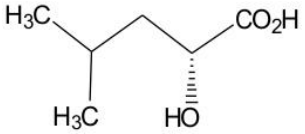

(C)

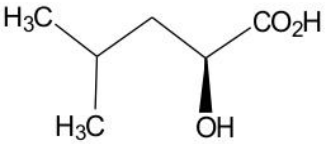

(D)

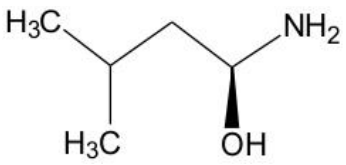

34. The correct statement(s) about Cr^{2+} and Mn^{3+} is(are)
[Atomic numbers of Cr=24 and Mn= 25]

(A) Cr^{2+} is a reducing agent
(B) Mn^{3+} is an oxidizing agent
(C) Both Cr^{2+} and Mn^{3+} exhibit d^4 electronic configuration
(D) When Cr^{2+} is used as a reducing agent, the chromium ion attains d^5 electronic configuration

35. Copper is purified by electrolytic refining of blister copper. The correct statement(s) about this process is(are)

(A) Impure Cu strip is used as cathode
(B) Acidified aqueous CuSO4 is used as electrolyte
(C) Pure Cu deposits at cathode
(D) Impurities settle as anode-mud

36. Fe^{3+} is reduced to Fe^{2+} by using

(A) H_2O_2 in presence of NaOH
(B) Na_2O_2 in water
(C) H_2O_2 in the presence of H_2SO_4
(D) Na_2O_2 in the presence of H_2SO_4

37.

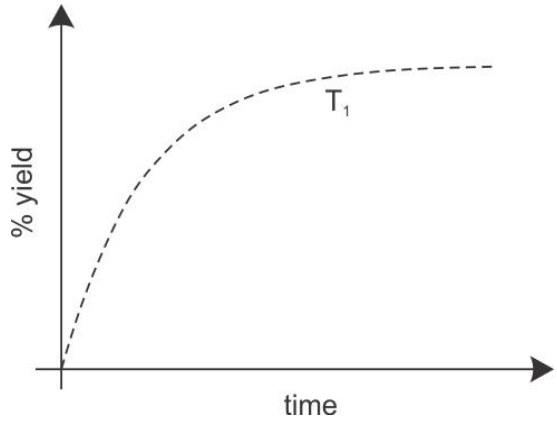

The % yield of ammonia as a function of time in the reaction

$N_2(g)+3H_2(g) \rightleftharpoons 2NH_3(g),\ \Delta H<0$

at (P, T_1) is given below.

If this reaction is conducted at (P, T_2), with T2>T1, the % yield of ammonia as a function of time is represented by

(A)

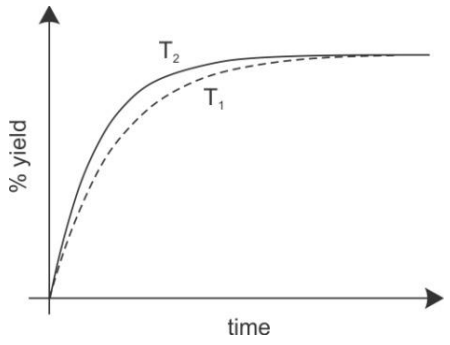
T2
T1
% yield
time

(B)

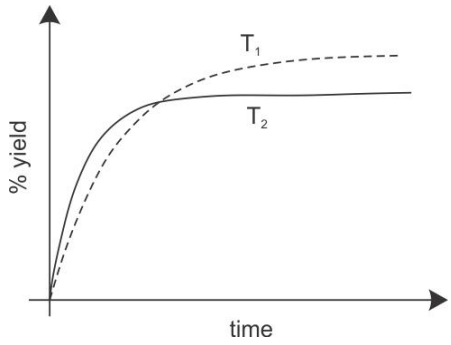
T1
T2
% yield
time

(C)

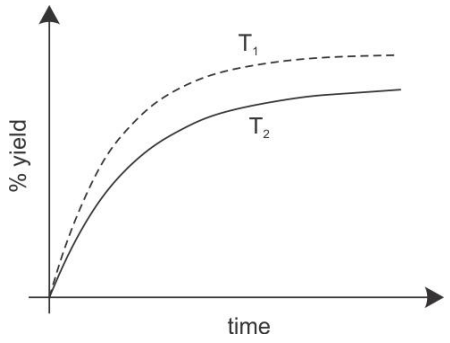
T1
T2
% yield
time

(D)

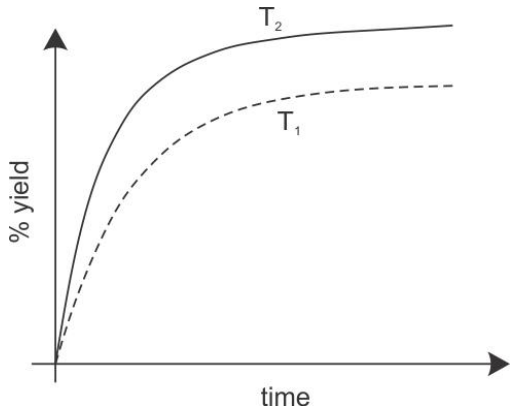
T2
T1
% yield
time

38. If the unit cell of a mineral has cubic close packed (ccp) array of oxygen atoms with m fraction of octahedral holes occupied by aluminium ions and n fraction of tetrahedral holes occupied by magnesium ions, m and n, respectively are

(A) $\frac{1}{2}, \frac{1}{8}$

(B) $1, \frac{1}{4}$

(C) $\frac{1}{2}, \frac{1}{2}$

(D) $\frac{1}{4}, \frac{1}{8}$

SECTION 3 (Maximum Marks:16)

- This section contains TWO questions
- Each question two columns, Column I and Column II
- Column I has four entries (A), (B), (C) and (D)
- Column II has five entries (P), (Q), (R), (S) and (T)
- Match the entries in Column I with Column II
- One or more entries in Column I may match with one or more entries in Column II
- The ORS contains a 4x5 matrix whose layout will be similar to the one shown below:
- For each entry in Column I, darken the bubbles of all the matching entries. For example, if entry (A) in Column I matches with entries (Q), (R) and (T), then darken these three bubbles in the ORS. Similarly for entries (B), (C) and (D).
- Marking scheme:
  <u>For each entry in Column I,</u>
  +2 if only the bubble(s) corresponding to the correct match(es) is(are) darkened
  0 if none of the bubbles is darkened
  -1 In all other cases

39. Match the anionic species given in Column I that are present in the ore(s) given in Column II

Column I	Column II
(A) Carbonate	(P) Siderite
(B) Sulphide	(Q) Malachite
(C) Hydroxide	(R) Bauxite
(D) Oxide	(S) Calamine
	(T) Argentite

40. Match the thermodynamic processes given under Column I with the expressions given Column II.

Column I	Column II
(A)Freezing of water at 273K and 1 atm	(P) q = 0
(B)Expansion of 1 mol of an ideal gas into a vacuum under isolated conditions	(Q) w=0
(C) Mixing of equal volumes of two ideal gasses at constant temperature and pressure in an isolated container	(R) $\Delta S_{sys} < 0$
(D) Reversible heating of H_2(g) at 1 atm from 300K to 600K, followed by reversible cooling to 300K at 1 atm	(S) $\Delta U = 0$
	(T) $\Delta G = 0$

PART III: MATHEMATICS

SECTION 1 (Maximum Marks: 32)

- This section contains **EIGHT** questions
- The answer to each question is a **SINGLE DIGIT INTEGER** ranging from 0 to 9, both inclusive
- For each question, darken the bubble corresponding to the correct integer in the ORS
- Marking scheme :
  +4 If the bubble corresponding to the answer is darkened
  0 In all other cases

41. The number of distinct solutions of the equation

$$\frac{5}{4}\cos^2 2x + \cos^4 x + \sin^4 x + \cos^6 x + \sin^6 x = 2$$

in the interval $[0, 2\pi]$ is

42. Let the curve C be the mirror image of the parabola $y^2 = 4x$ with respect to the line $x + y + 4 = 0$. If A and B are the points of intersection of C with the line $y = -5$, then the distance between A and B is

43. The minimum number of times a fair coin needs to be tossed, so that the probability of getting at least two heads is at least 0.96, is

44. Let n be the number of ways in which 5 boys and 5 girls can stand in a queue in such a way that all the girls stand consecutively in the queue. Let m be the number of ways in which 5 boys and 5 girls can stand in a queue in such a way that exactly four girls stand consecutively in the queue. Then the value of $\frac{m}{n}$ is

45. If the normals of the parabola $y^2 = 4x$ drawn at the end points of its latus rectum are tangents to the circle $(x-3)^2 + (y+2)^2 = r^2$, then the value of r^2 is

46. Let $f : R \to R$ be a function defined by $f(x) = \begin{cases} [x], & x \le 2 \\ 0, & x > 2 \end{cases}$, where [x] is the greatest integer less than or equal to x. If $I = \int_{-1}^{2} \frac{xf(x^2)}{2 + f(x+1)}\,dx$, then the value of $(4I - 1)$ is

47. A cylindrical container is to be made from certain solid material with the following constraints: It has a fixed inner volume of V mm^3, has a 2 mm thick solid wall and is open at the top. The bottom of the container is a solid circular disc of thickness 2 mm and is of radius equal to the outer radius of the container.

If the volume of the material used to make the container is minimum when the inner radius of the container is 10 mm, then the value of $\frac{V}{250\pi}$ is

48. Let $F(x) = \int_{x}^{x^2+\frac{\pi}{6}} 2\cos^2 t\,dt$ for all x ϵ R and $f:\left[0,\frac{1}{2}\right] \to [0,\infty)$ be a continues function. For $a \in \left[0,\frac{1}{2}\right]$, if $F'(a)+2$ is the area of the region bounded by x = 0, y = 0, y = f(x) and $x = a$, then f(0) is

SECTION 2 (Maximum Marks: 40)

- This section contains **TEN** questions
- Each question has **FOUR** options (A), (B), (C) and (D). **ONE OR MORE THAN ONE** of these four option(s) is (are) correct
- For each question, darken the bubble(s) corresponding to all the correct option(s) in the ORS
- Marking scheme :
  +4 If the bubble corresponding to all the correct options(s) is (are) darkened
  0 If none of the bubbles is darkened
  -2 In all other cases

49. Let X and Y be two arbitrary, 3×3, non-zero, skew-symmetric matrices and Z be an arbitrary 3×3, non-zero, symmetric matrix. Then which of the following matrices is (are) skew symmetric?

(A) $Y^3Z^4 - Z^4Y^3$ (B) $X^{44} + Y^{44}$
(C) $X^4Z^3 - Z^3X^4$ (D) $X^{23} + Y^{23}$

50. Which of the following values of α satisfy the equation

$$\begin{vmatrix} (1+\alpha)^2 & (1+2\alpha)^2 & (1+3\alpha)^2 \\ (2+\alpha)^2 & (2+2\alpha)^2 & (2+3\alpha)^2 \\ (3+\alpha)^2 & (3+2\alpha)^2 & (3+3\alpha)^2 \end{vmatrix} = -648\alpha?$$

(A) –4 (B) 9 (C) –9 (D) 4

51. In R^3, consider the planes $P_1 : y = 0$ and $P_2 : x + z = 1$. Let P_3 be a plane, different from P_1 and P_2, which passes through the intersection of P_1 and P_2. If the distance of the point (0, 1, 0) from P_3 is 1and the distance of a point (α, β, γ) from P_3 is 2, then which of the following relations is (are) true?

(A) $2\alpha + \beta + 2\gamma + 2 = 0$
(B) $2\alpha - \beta + 2\gamma + 4 = 0$
(C) $2\alpha + \beta - 2\gamma - 10 = 0$
(D) $2\alpha - \beta + 2\gamma - 8 = 0$

52. In R^3, let L be a straight line passing through the origin. Suppose that all the points on L are at a constant distance from the two planes $P_1 : x + 2y - z + 1 = 0$ and $P_2 : 2x - y + z - 1 = 0$. Let M be the locus of the feet of the perpendiculars drawn from the points on L to the plane P_1. Which of the following point lie (s) on M?

(A) $\left(0, -\frac{5}{6}, -\frac{2}{3}\right)$
(B) $\left(-\frac{1}{6}, -\frac{1}{3}, \frac{1}{6}\right)$
(C) $\left(-\frac{5}{6}, 0, \frac{1}{6}\right)$
(D) $\left(-\frac{1}{3}, 0, \frac{2}{3}\right)$

53. Let P and Q be distinct points on the parabola $y^2 = 2x$ such that a circle with PQ as diameter passes through the vertex O of the parabola. If P lies in the first quadrant and the area of the triangle ΔOPQ is $3\sqrt{2}$, then which of the following is (are) the co ordinates of P?

(A) $\left(4, 2\sqrt{2}\right)$
(B) $\left(9, 3\sqrt{2}\right)$
(C) $\left(\frac{1}{4}, \frac{1}{\sqrt{2}}\right)$
(D) $\left(1, \sqrt{2}\right)$

54. Let y(x) be a solution of the differential equation $(1 + e^x)y' + ye^x = 1$. If $y(0) = 2$, then which of the following statement is (are) true?

(A) $y(-4) = 0$
(B) $y(-2) = 0$
(C) y(x) has a critical point in the interval $(-1, 0)$
(D) y(x) has no critical point in the interval $(-1, 0)$

55. Consider the family of all circles whose centers lie on the straight line y = x. If this family of circles is represented by the differential equation $Py'' + Qy' + 1 = 0$, where P, Q are functions of x, y and y' $\left(\text{here } y' = \frac{dy}{dx}, y'' = \frac{d^2y}{dx^2}\right)$, then which of the following statement is (are) true ?

(A) $P = y + x$
(B) $P = y - x$
(C) $P + Q = 1 - x + y + y' + (y')^2$
(D) $P - Q = x + y - y' - (y')^2$

56. Let g = R → R be a differentiable function with g(0) = 0, g'(0) = 0 and g'(1) ≠ 0. Let

$$f(x)=\begin{cases}\dfrac{x}{|x|}g(x), & x\neq 0\\ 0, & x=0\end{cases}$$

And $h(x)=e^{|x|}$ for all x ϵ R. Let (f oh) (x) denote f(h(x)) and (ho f)(x) denote h(f(x)). Then which of the following is (are) true?

(A) f is differentiable at x = 0
(B) h is differentiable at x = 0
(C) f oh is differentiable at x = 0
(D) ho f is differentiable at x = 0

57. Let $f(x)=\sin\left(\frac{\pi}{6}\sin\left(\frac{\pi}{2}\sin x\right)\right)$ for all x ϵ R and $g(x)=\frac{\pi}{2}\sin x$ for all x ϵ R. Let $(f\,o\,g)(x)$ denote $f\{g(x)\}$ and (gof)(x) denote g(f(x)). Then which of the following is (are) true ?

(A) Range of f is $\left[-\frac{1}{2},\frac{1}{2}\right]$
(B) Range of $f\,o\,g$ is $\left[-\frac{1}{2},\frac{1}{2}\right]$
(C) $\lim\limits_{x\to 0}\frac{f(x)}{g(x)}=\frac{\pi}{6}$
(D) There is an x ϵ R such that (g of) (x) = 1

58. Let ΔPQR be a triangle. Let $\vec{a}=\overrightarrow{QR}$, $\vec{b}=\overrightarrow{RP}$ and $\vec{c}=\overrightarrow{PQ}$. If $|\vec{a}|=12$, $|\vec{b}|=4\sqrt{3}$ and $\vec{b}.\vec{c}=24$, then which of the following is (are) true?

(A) $\frac{|\vec{c}|^2}{2}-|\vec{a}|=12$
(B) $\frac{|\vec{c}|^2}{2}+|\vec{a}|=30$
(C) $|\vec{a}\times\vec{b}+\vec{c}\times\vec{a}|=48\sqrt{3}$
(D) $\vec{a}.\vec{b}=-72$

SECTION 3 (Maximum Marks: 16)

- This section contains **TWO** questions
- Each question contains two columns, **Column I** and **Column II**
- **Column I** has **four** entries (A), (B), (C) and (D)
- **Column II** has **five** entries (P), (Q), (R), (8) and (T)
- Match the entries in **Column I** with the entries in **Column II**
- One or more entries in **Column I** may match with one or more entries in **Column II**
- The OR8 contains a 4 × 5 matrix whose layout will be similar to the one shown below:

(A)	(P)	(Q)	(R)	(S)	(T)
(B)	(P)	(Q)	(R)	(S)	(T)
(C)	(P)	(Q)	(R)	(S)	(T)
(D)	(P)	(Q)	(R)	(S)	(T)

- For each entry in **Column I**, darken the bubbles of all the matching entries. For example, if entry (A) in **Column I** matches with entries (Q), (R) and (T), then darken these three bubbles in the ORS. Similarly, for entries (B), (C) and (D).
- Marking scheme:
  <u>For each entry in **Column I**</u>
  +2 If only the bubble(s) corresponding to all the correct match(es) is(are) darkened
  0 If none of the bubbles is darkened
  –1 In all other cases

59.

Column I	**Column II**
(A) In R^2, If the magnitude of the projection Vector of the vector $\alpha\hat{i}+\beta j$ on $\sqrt{3}\hat{i}+j$ is $\sqrt{3}$ and if $\alpha=2+\sqrt{3}\beta$, then possible values (s) of $\lvert\alpha\rvert$ is (are)	(P) 1
(B) Let a and b real numbers such that the function $f(x)=\begin{cases}-3ax^2-2, & x<1\\ bx+a^2, & x\geq 1\end{cases}$ is differentiable for all x ϵ R. Then possible values(s) of a is (are)	(Q) 2

(C) Let $\omega \neq 1$ be a complex cube root of unity. If $(3-3\omega+2\omega^2)^{4n+3}+(2+3\omega-3\omega^2)^{4n+3}+(-3+2\omega+3\omega^2)^{4n-3}=0$, Then the possible value(s) of n is (are) — (R) 3

(D) Let the harmonic mean of two positive real Numbers a and b be 4. If q is a positive real Number such that $a, 5, q, b$ is an arithmetic progression, then the value(s) of $|q-a|$ is (are) — (S) 4

(T) 5

60.

Column I	Column II
(A) In a triangle ΔXYZ, let a, b and c be the lengths of the sides opposite to the angles X, Y, and Z respectively. If $2(a^2-b^2)=c^2$ and $\lambda=\frac{\sin(X-Y)}{\sin Z}$, then possible values of n for which $\cos(n\pi\lambda)=0$ is (are)	(P) 1
(B) In a triangle ΔXYZ, let a, b and c be the length of the sides opposite to the angles X, Y and Z, respectively . If $1+\cos 2X-2\cos 2Y=2\sin X\sin Y$, then possible value(s) of $\frac{a}{b}$ is (are)	(Q) 2
(C) In R^2, let $\sqrt{3}\hat{i}+\hat{j}, \hat{i}+\sqrt{3}\hat{j}$ and $\beta\hat{i}+(1-\beta)\hat{j}$ be the positon vectors of X, Y and Z with respect to the origin O, respectively. If the distance of Z from the bisector of the acute angle of $\overrightarrow{OX}$ with $\overrightarrow{OY}$ is $\frac{3}{\sqrt{2}}$, then possible value(s) of $\lvert\beta\rvert$ is (are)	(R) 3
(D) Suppose that $F(\alpha)$ denotes the ara of the Region bounded by $x=0$, $x=2$, $y^2=4x$ And $y=\lvert\alpha x-1\rvert+\lvert\alpha x-2\rvert+ax$, where $\alpha \in \{0, 1\}$. Then the value(s) of $F(\alpha)+\frac{8}{3}\sqrt{2}$, When $\alpha=0$ and $\alpha=1$, is (are)	(S) 5
	(T) 6